Year 4 Maths **Term 2 Week 3 Lesson 3**

Click on the live worksheet link to answer the questions.

LO: Tell and write the time to the minute, including quarter past/half past -the hour.

We will be focusing on past today.

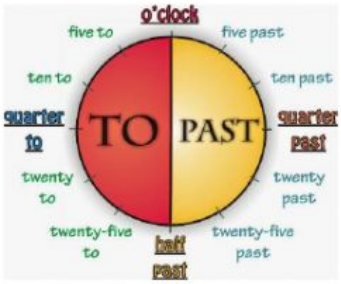

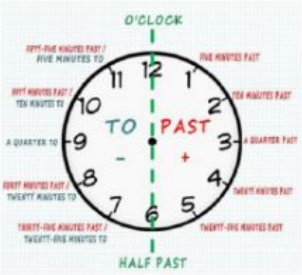

Challenge 1. Match the correct time with each clock.

1. 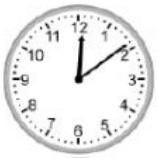	a. Twenty-three minutes **past** nine.
2. 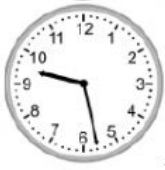	b. Nine minutes **past** twelve.
3. 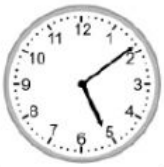	c. Eighteen minutes **past** eleven.
4 . 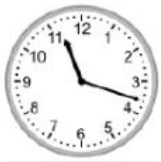	d. Nine minutes **past** five.

Challenge 2. Write the time in words for each clock. (fucus on the correct word order)

Example.

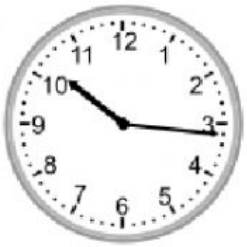

Sixteen minutes past ten.

1	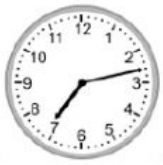	a. _____minutes past _____
2.	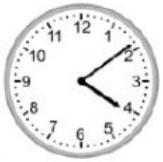	b. _____minutes past_____
3.	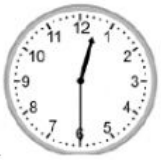	c.
4 .	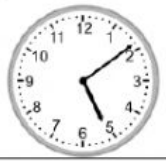	d.