LOS NÚMEROS

¿CUÁNTOS ANIMALES HAY?

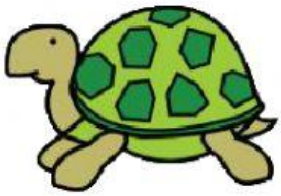

5 1 9

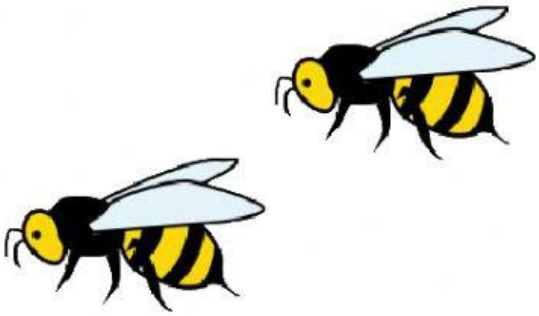

6 2 4

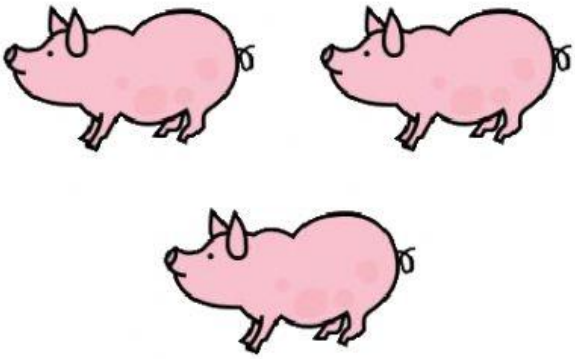

7 3 1

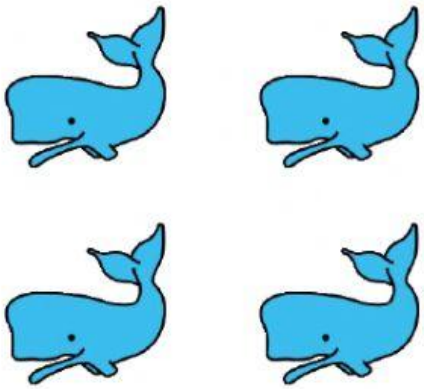

8 4 3

Autor pictogramas: Sergio Palao · Procedencia: ARASAAC (http://arasaac.org)
Licencia: CC (BY-NC-SA) · Propiedad: Gobierno de Aragon
Autora del material: Marta García Conejo

LOS NÚMEROS

¿CUÁNTOS ANIMALES HAY?

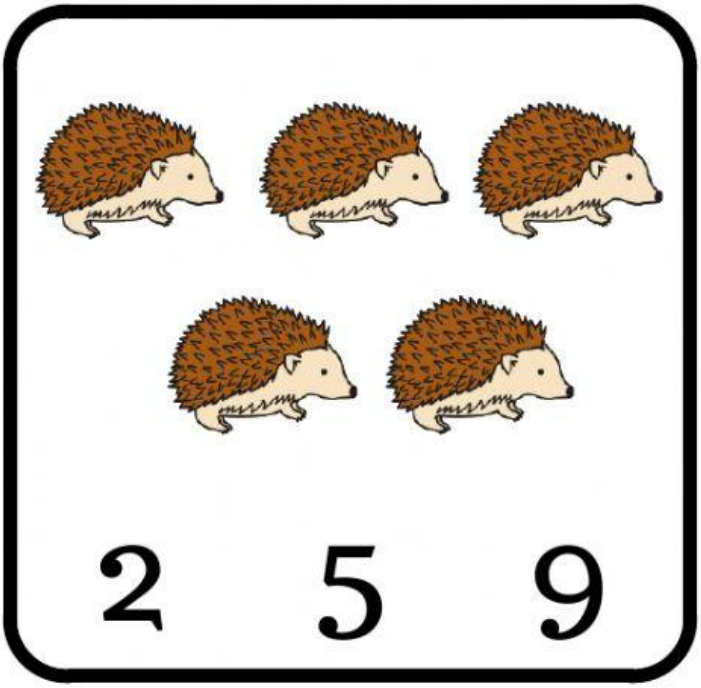

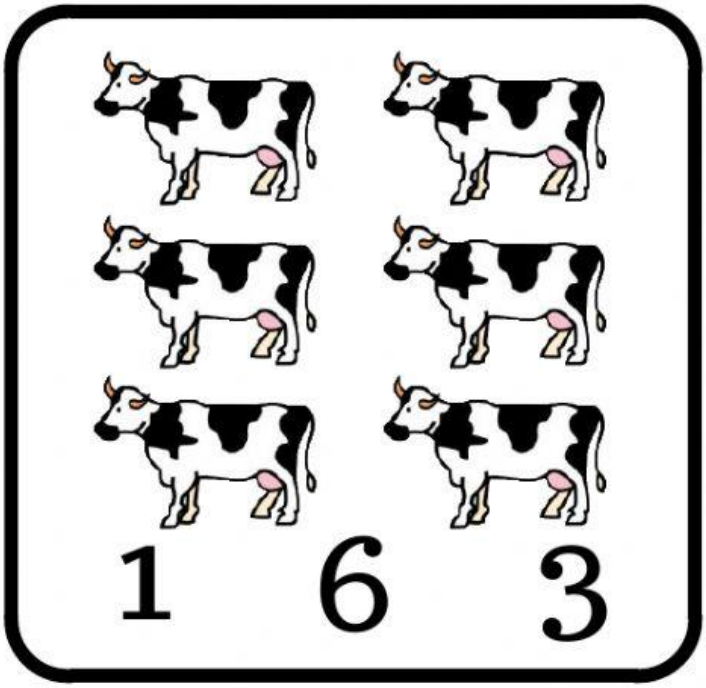

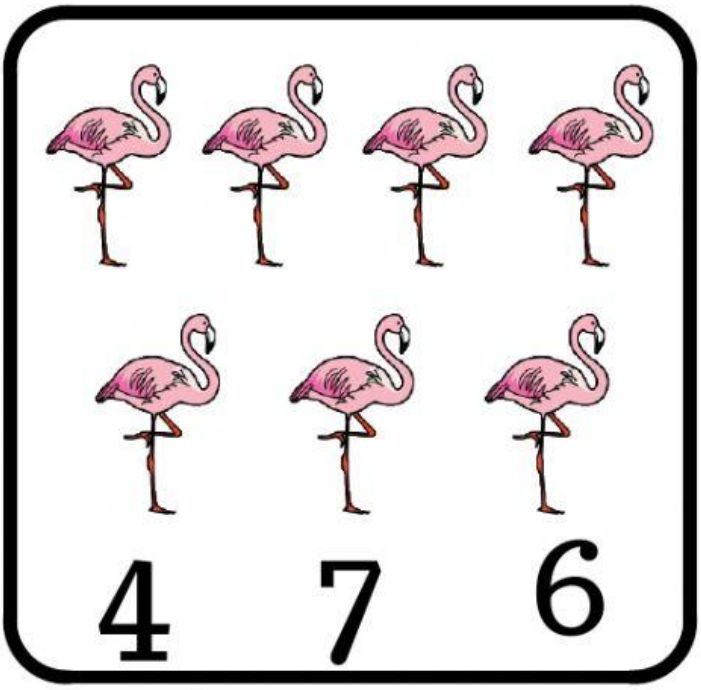

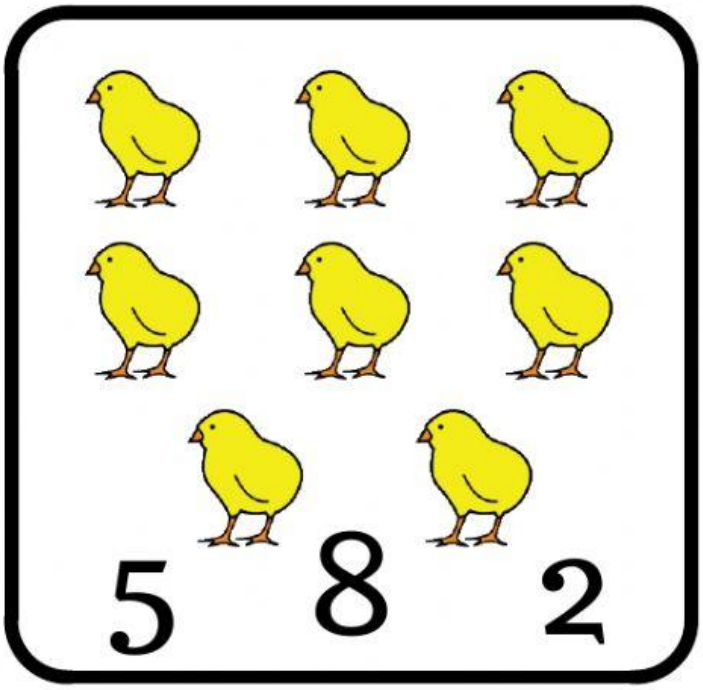

Autor pictogramas: Sergio Palao · Procedencia: ARASAAC (http://arasaac.org)
Licencia: CC (BY-NC-SA) · Propiedad: Gobierno de Aragon
Autora del material: Marta García Conejo

LOS NÚMEROS

¿CUÁNTOS ANIMALES HAY?

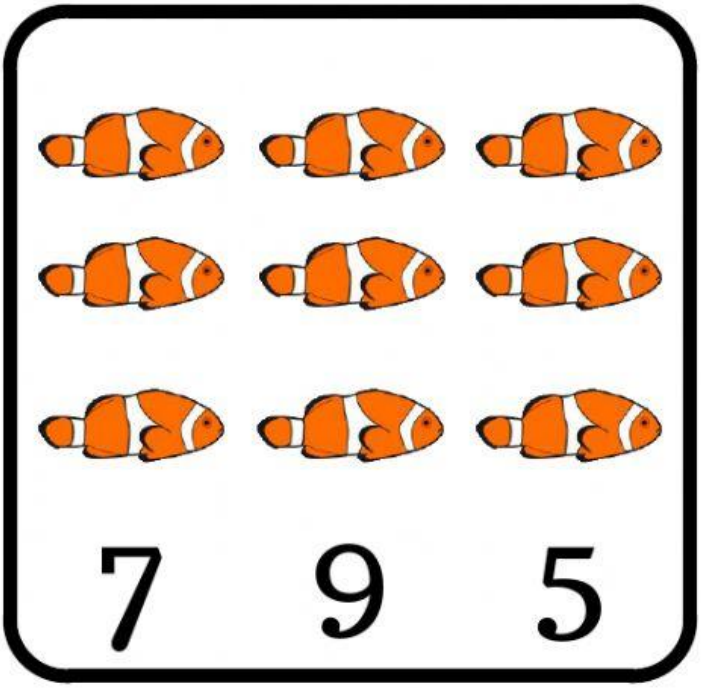

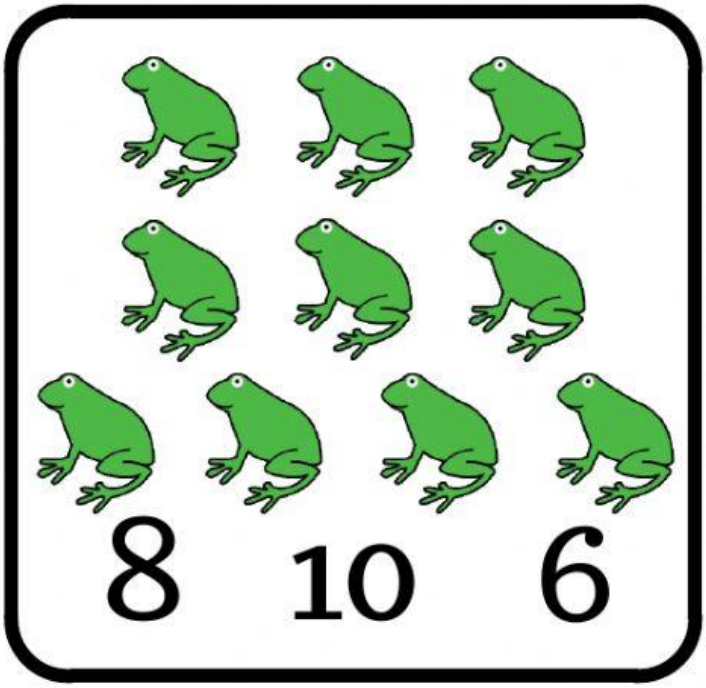

Autor pictogramas: Sergio Palao · Procedencia: ARASAAC (http://arasaac.org)
Licencia: CC (BY-NC-SA) · Propiedad: Gobierno de Aragon
Autora del material: Marta García Conejo