AREA OF 2D SHAPES

WRITE THE FORMULA OF EACH OF THE FOLLOWING SHAPES

SHAPES	FORMULA	SHAPES	FORMULA
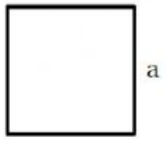		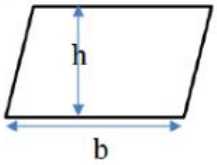	
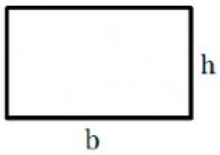		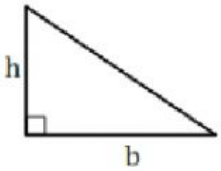	
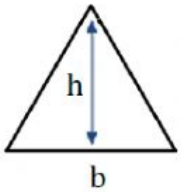		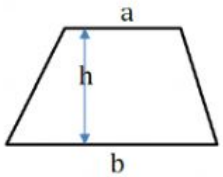	
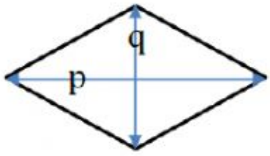		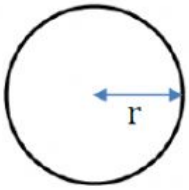	

$A = \pi r^2$ $A = bh$ $A = a^2$ $A = \frac{1}{2} pq$

$A = bh$ $A = \frac{1}{2} bh$ $A = \frac{1}{2} bh$

$A = \frac{1}{2} (a + b) h$

LIVEWORKSHEETS