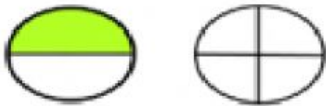
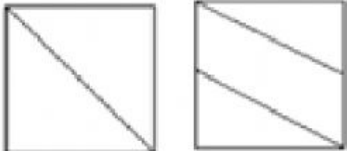



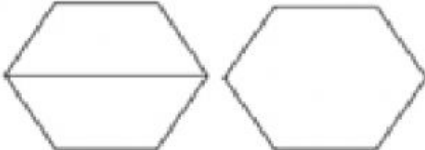

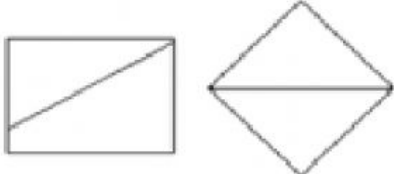


Name: _____

Date: _____

Complete the worksheet. Put an X on the one that shows a half.

| Introduction To Fractions (Half) | |
|---|--|
| Which picture have two equal parts, color both parts with different colors. www.fractionsworksheets.ca | |
| First one is done as an example | |
| 1.  | 2.  |
| 3.  | 4.  |
| 5.  | 6.  |
| 7.  | 8.  |