LESSON : THE LONGEST STEP

CLASS : II **SUBJECT : MATHS**

WHICH IS THE LONGEST OBJECT? (Estimate the length the objects with your fingers)

SELECT THE CORRECT OPTION:

S.NO.	OBJECTS			LONGEST OBJECT
1.	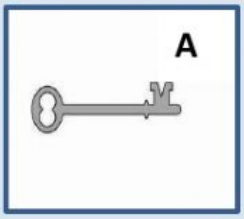 A	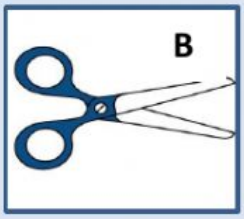 B	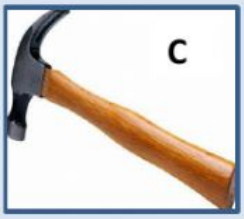 C	
2.	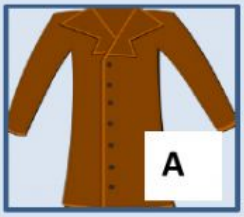 A	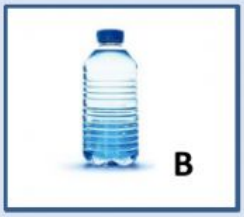 B	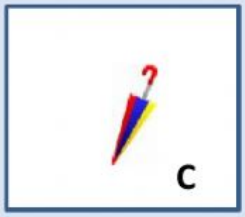 C	
3.	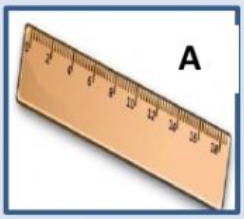 A	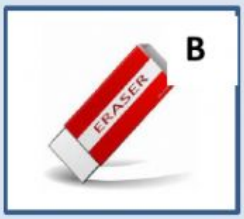 B	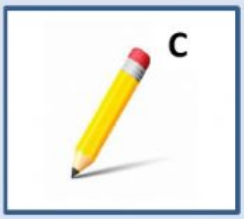 C	
4.	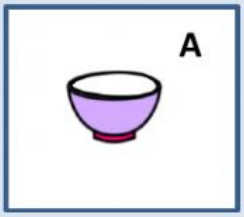 A	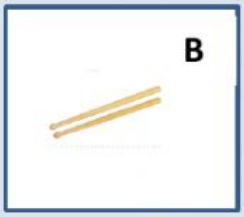 B	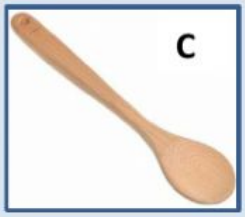 C	
5.	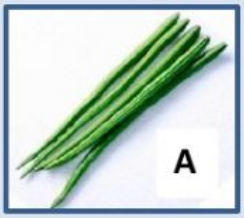 A	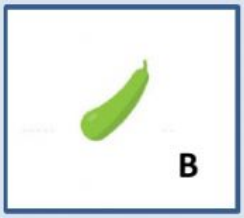 B	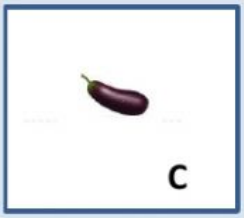 C	