LESSON : THE LONGEST STEP

CLASS : II **SUBJECT : MATHS**

WHICH IS THE LONGEST OBJECT? (Estimate the length the objects with your fingers)

DRAG AND DROP:

S.NO.	OBJECTS			LONGEST OBJECT
1.	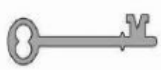	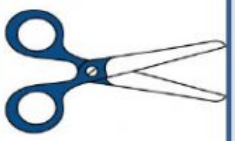	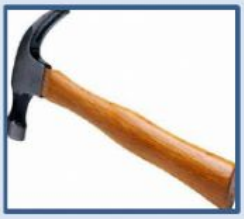	
2.	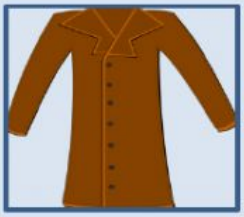	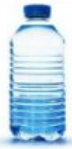	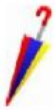	
3.	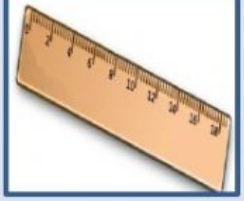	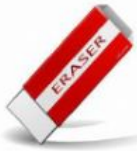	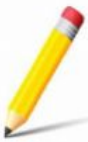	
4.	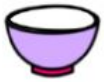	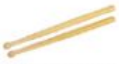	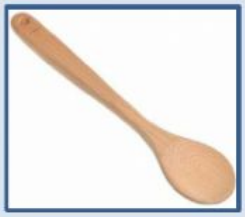	
5.	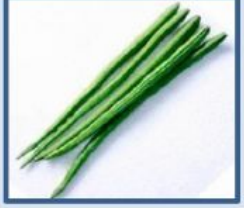	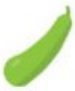	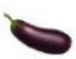	