PENYELENGGARA PENDIDIKAN YAYASAN SALIB SUCI
SD YOS SUDARSO SUBANG
Jl. Ahmad Yani No. 31 Subang 0260-411434

Kamis, 7 Januari 2021

Matematika KD 3.1 (Membilang dari 21-40)

A. Hitunglah benda di bawah ini !

1. 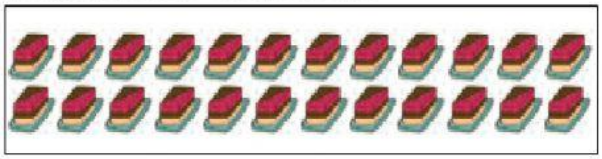

2. 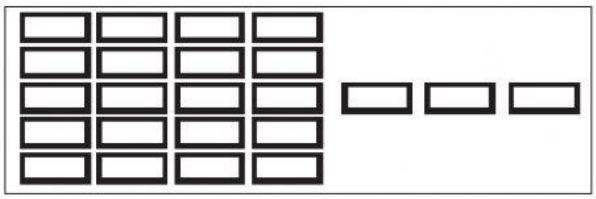

3. 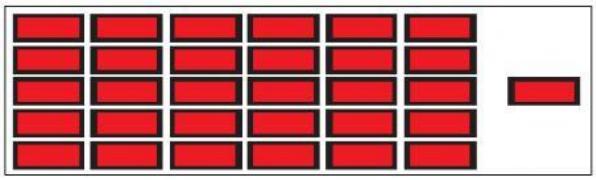

4. 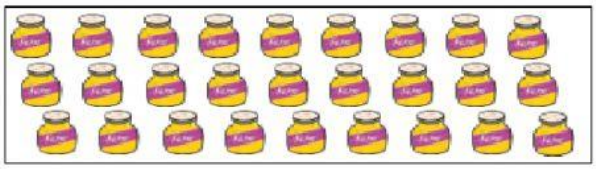

5. 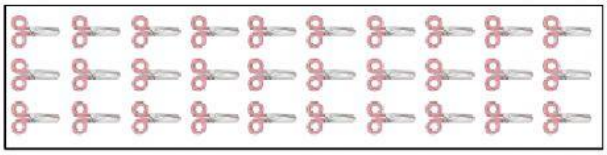

B. **Pasangkan gambar pada lambang bilangannya !**

6. 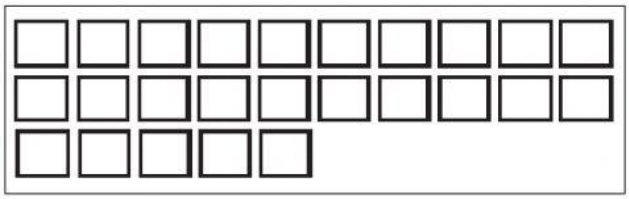

30

7. 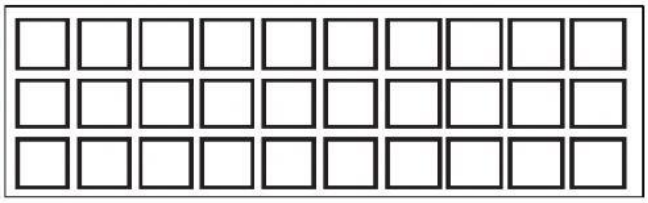

25

8. 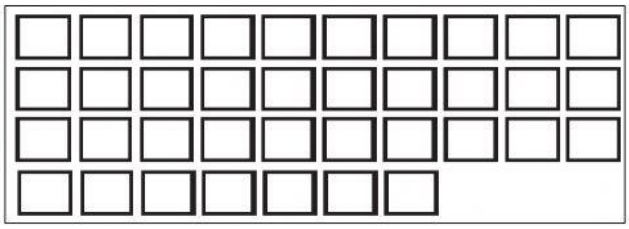

38

9. 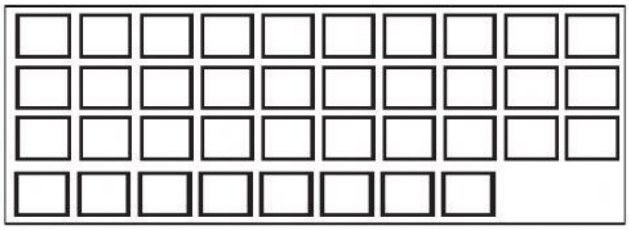

36

10. 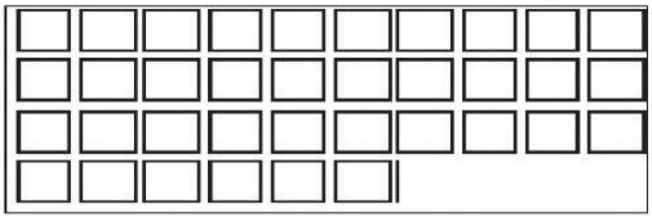

37