Centímetro y metro

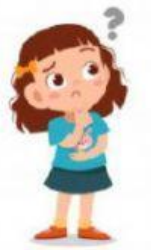

1.

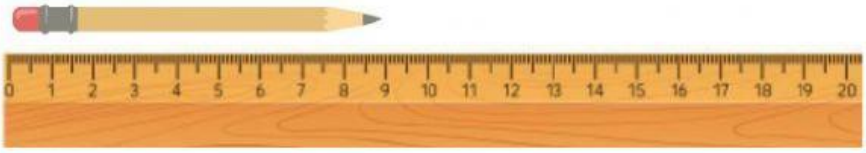

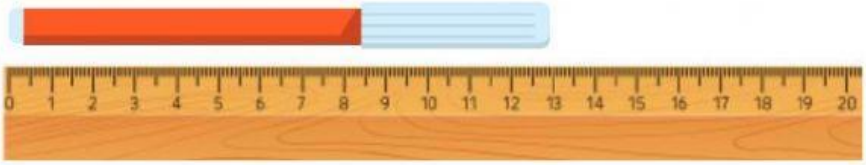

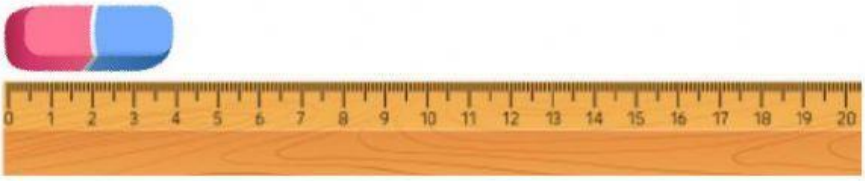

Escribe cuánto miden estos objetos.

2.

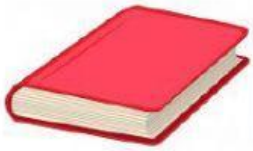

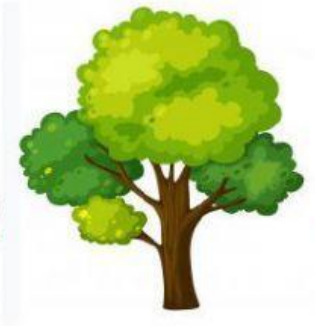

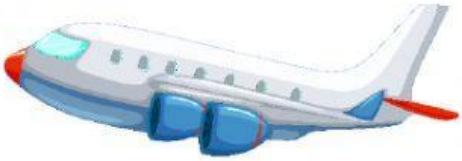

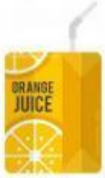

Relaciona.

70 m | 31 cm | 12 cm | 22 m