Name: _____

Sorting Earth's Surfaces

Directions: Sort the pictures of Earth's surfaces according to their properties.

Land

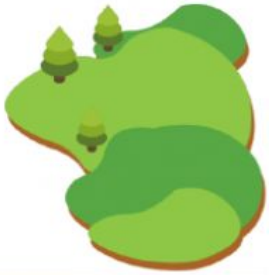

Water

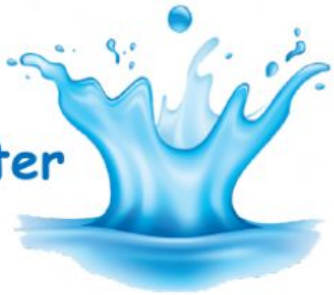

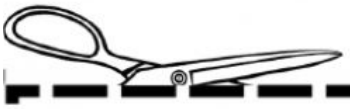

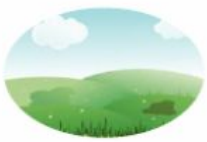

plains

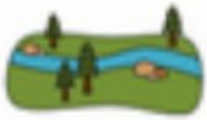

river

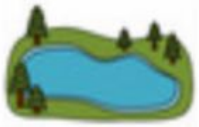

lake

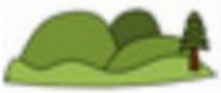

hills

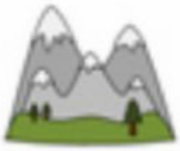

mountains

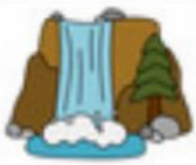

waterfall

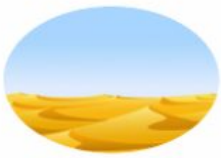

deserts

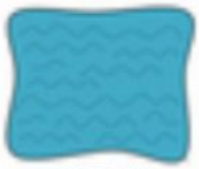

ocean