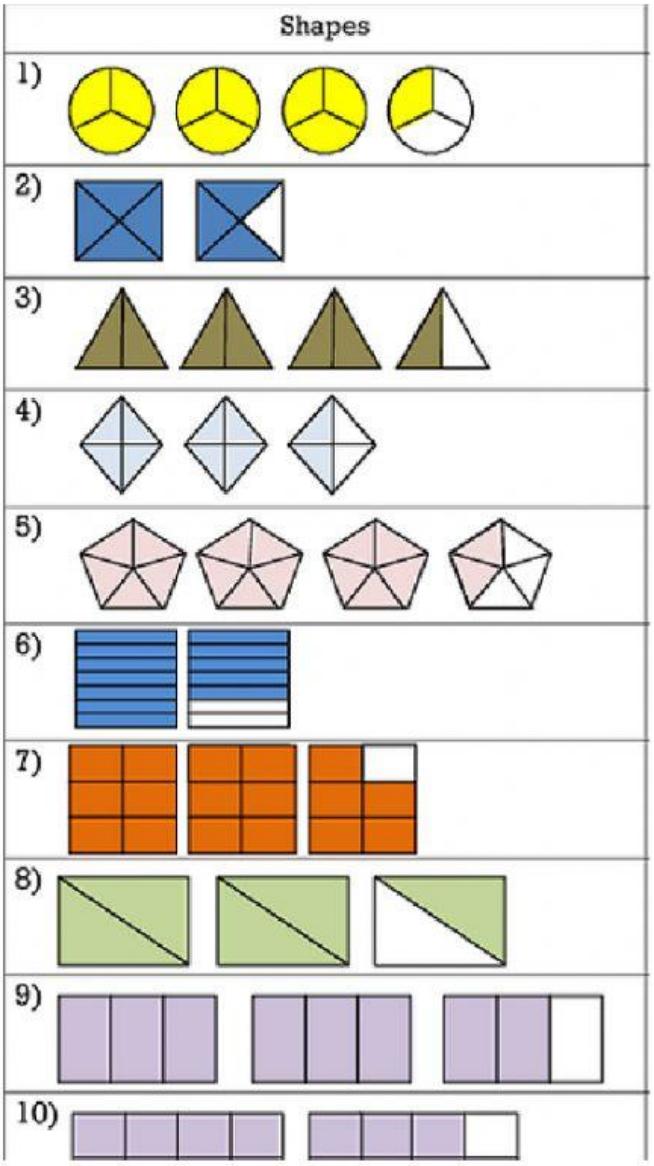

Q, Write Mixed fractions for the following Shapes.