Favorite Creature Companions at Hogwarts

Count up the creatures and answer the questions about the graph

Rats	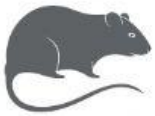	
Owls	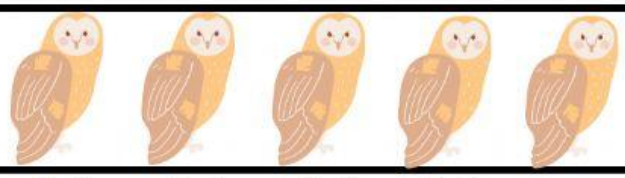	
Cats	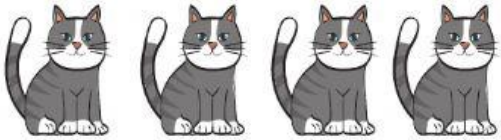	
Frogs	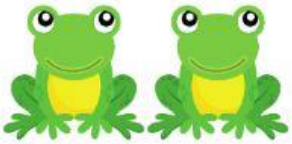	

Answer the question:

Which animal has the most?

rat

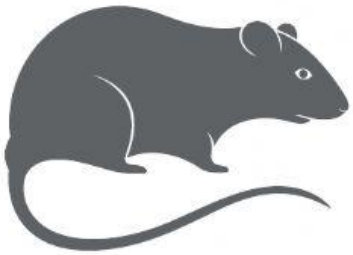

owl

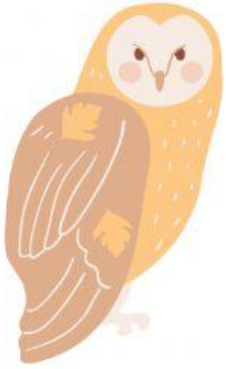

Which animal has the least?

Which number is more?

1

5

Do any animals have the same amount?

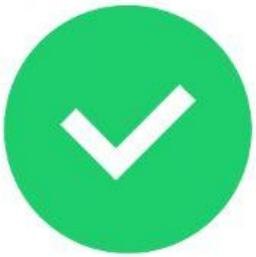

yes

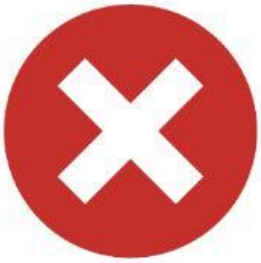

no