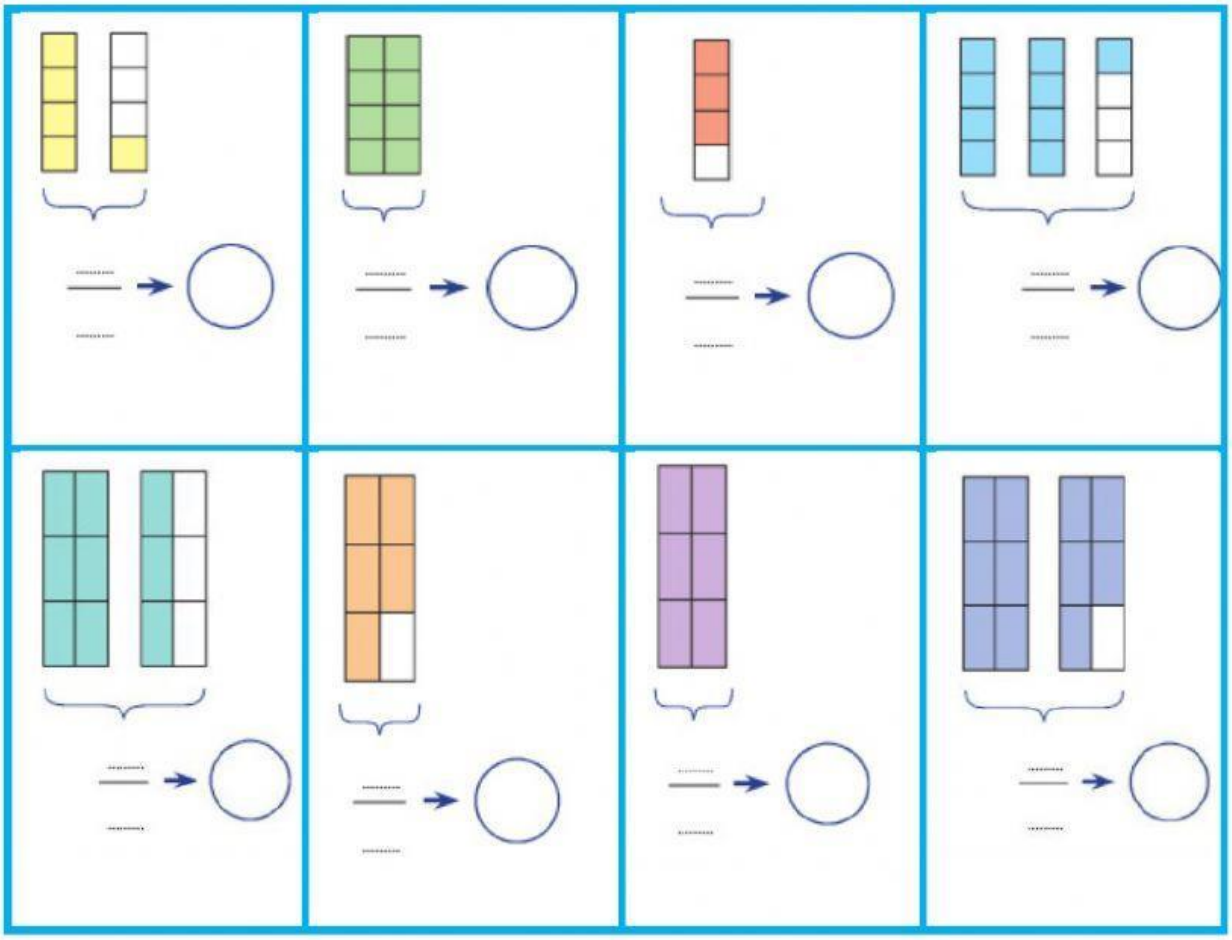

SCRIVI LA FRAZIONE CORRISPONDENTE ALLE PARTI COLORATE E INDICA SE SI TRATTA DI PROPRIA (P), IMPROPRIA (I), APPARENTE (A).

LIVEWORKSHEETS

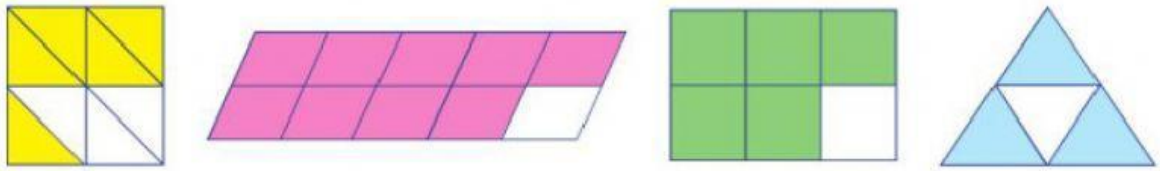

COLLEGA LE FRAZIONI PROPRIE ALLA RISPETTIVA RAPPRESENTAZIONE.

9/10 **5/6** **5/8** **3/4**

LIVEWORKSHEETS