Identify Fractions Pretest **Name_____**

FRACTION	Number of selected (red) parts	Number of parts in whole circle	Write the number symbol for this fraction	Write the word name for this fraction
1. 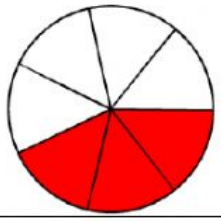				
2. 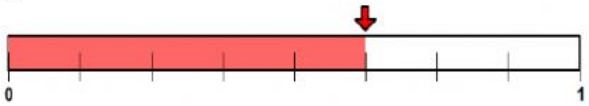				
3. 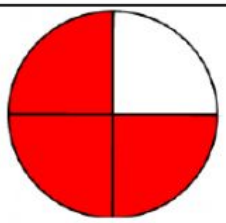				
4. 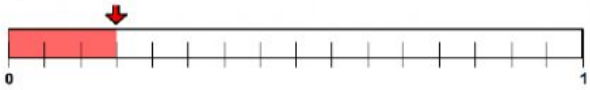				
5. 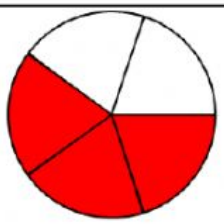				
6. 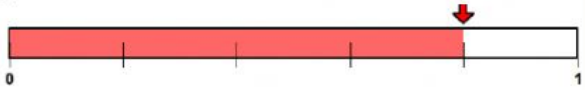				