1.Write the names of the given figures:

1. 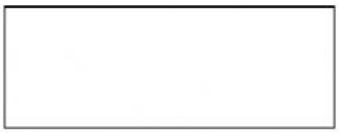	
2. 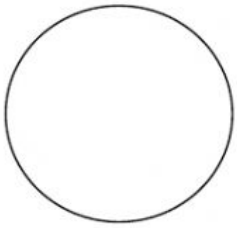	
3. 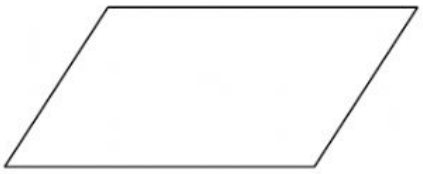	
4. 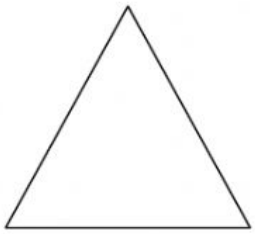	

2.

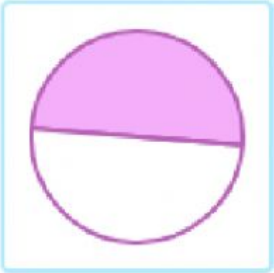

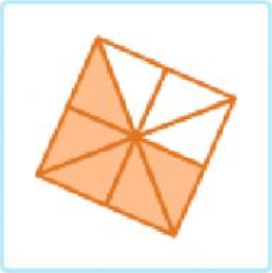

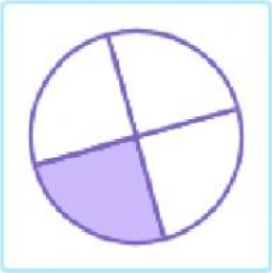

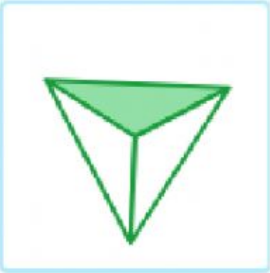

Choose the correct fraction for the shaded parts.

$\frac{1}{3}$	$\frac{5}{8}$	$\frac{1}{2}$	$\frac{1}{4}$