Gases, Liquids and Solids

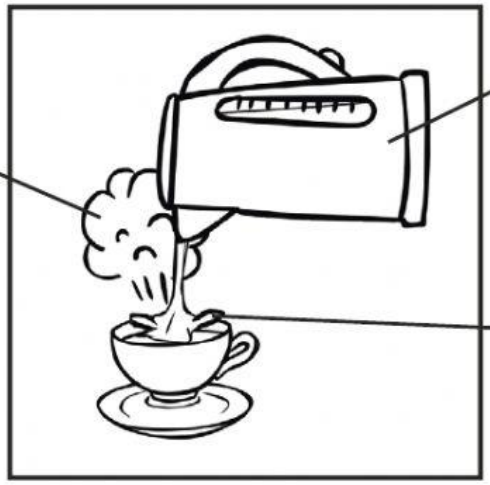

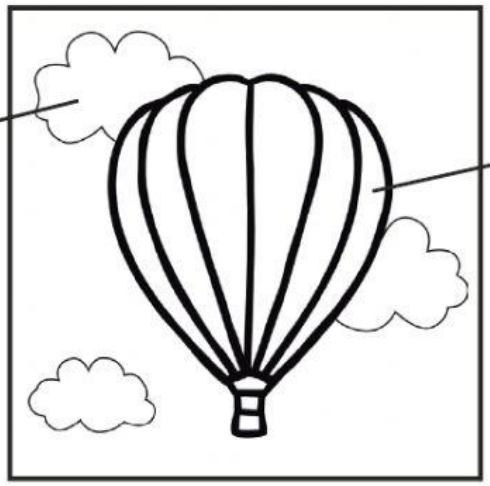

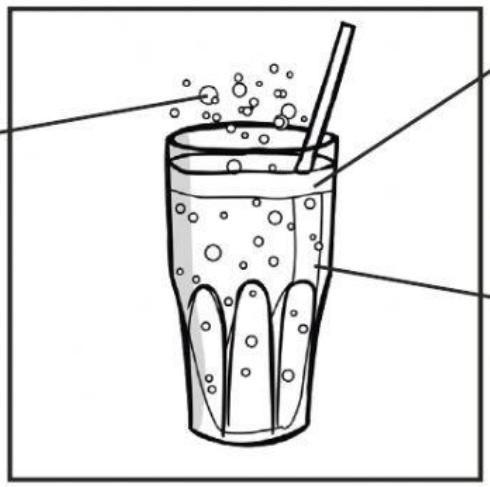

Look at the diagrams below. Write in each box whether the labelled part is a gas, liquid or a solid.