Name: _____

Sorting Earth's Surfaces

Directions: Sort the pictures to match the color and sort Earth's surfaces according to their properties

Land

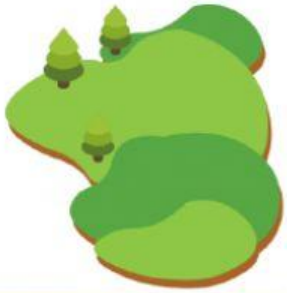

Water

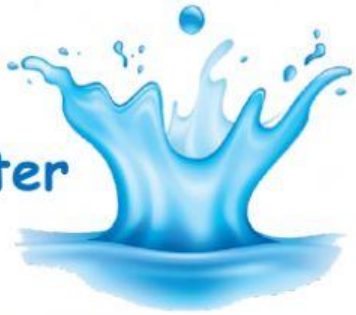

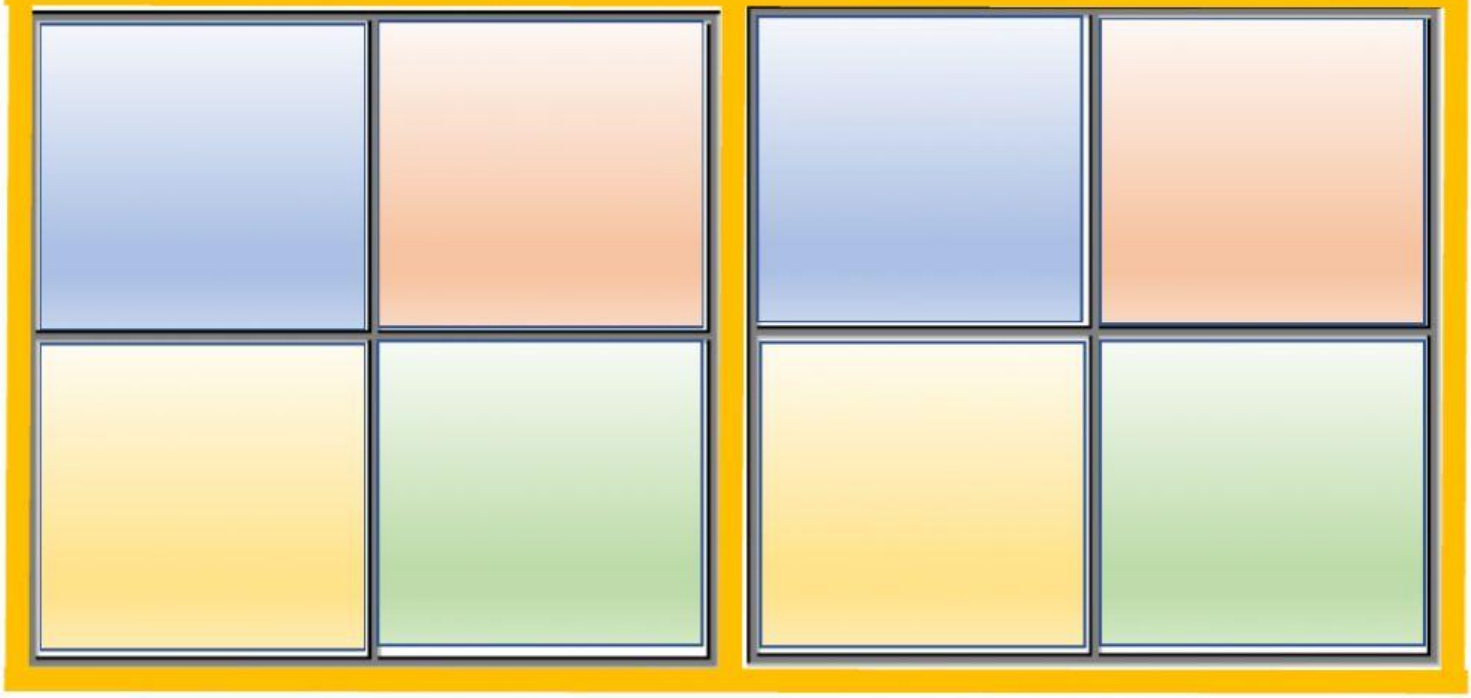

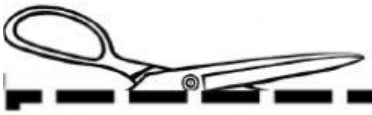

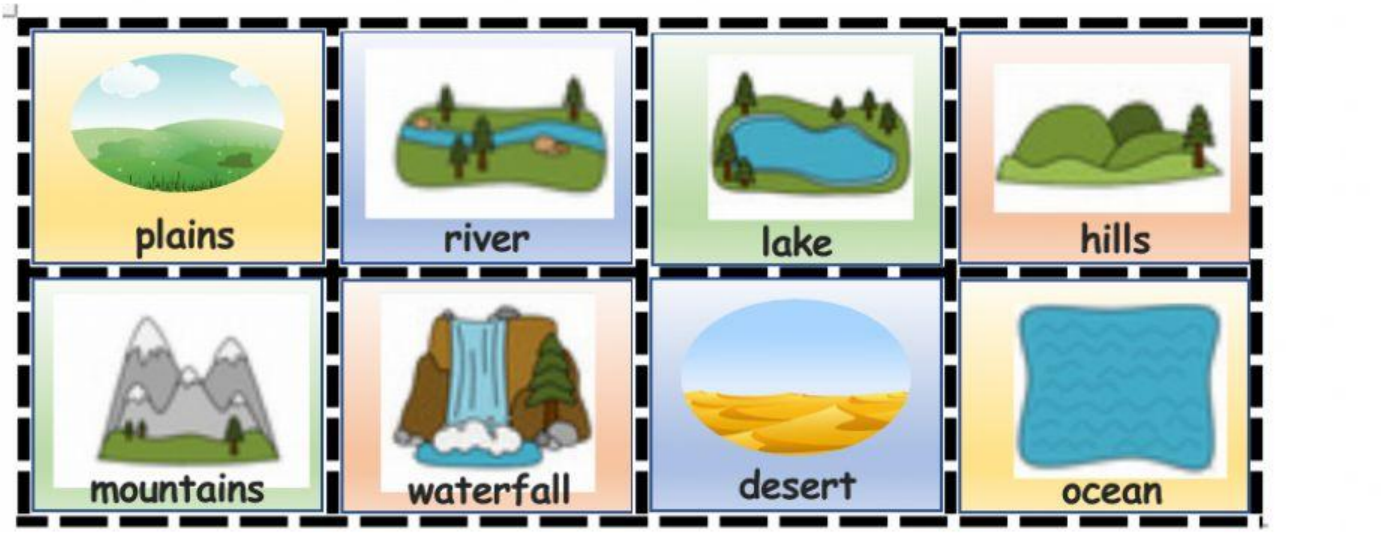