Matematik (Isipadu cecair)

Nama murid: _____

Lihat dan baca isipadu cecair itu, pilih betul (√) atau salah (x) berdasarkan labelnya.

1.
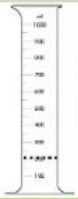
200 ml

✓ ✗

2.
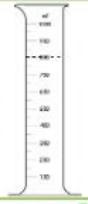
900 ml

✓ ✗

3.
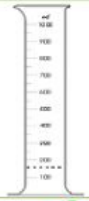
100 ml

✓ ✗

4.
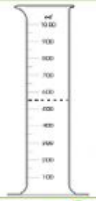
550 ml

✓ ✗

5.
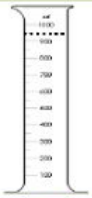
950 ml

✓ ✗

6.
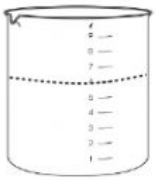
5 liter

✓ ✗

7.
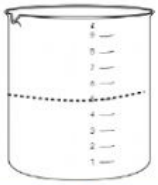
4 liter

✓ ✗

8.
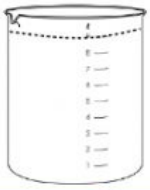
9 liter

✓ ✗

9.
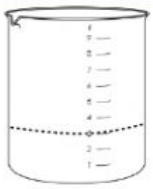
2 liter

✓ ✗

10.
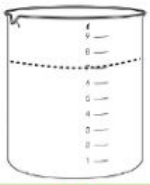
7 liter

✓ ✗