Name_____Date_____

Learning target: I can identify angles and lines.

Direction: Label the following lines or angles with the correct names.

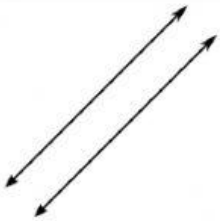

line:_____

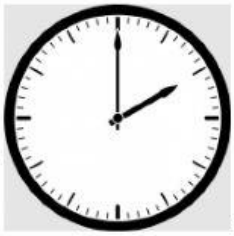

angle:_____

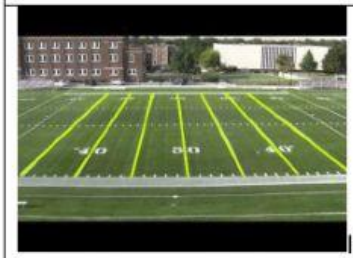

line_____

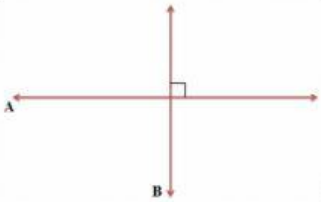

line_____

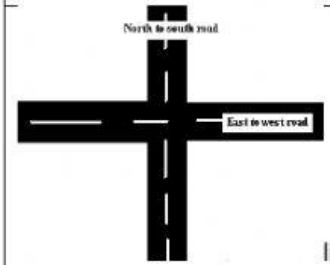

line_____

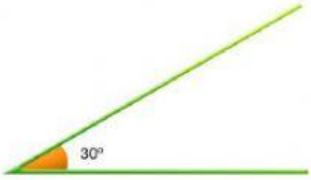

angle_____

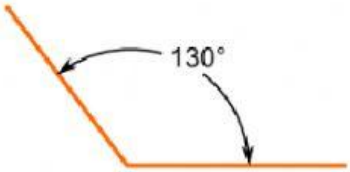

angle_____

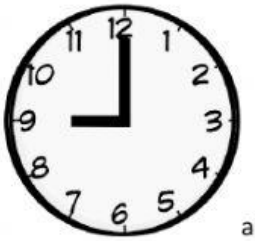

angle_____

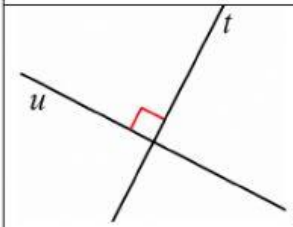

angle_____

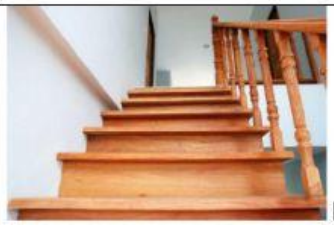

line_____

LIVEWORKSHEETS

Name_____Date_____

Learning target: I can identify angles and lines.

Direction: Label the following lines or angles with the correct names.

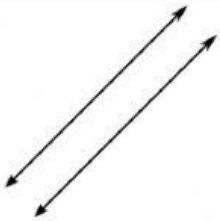

line:_____

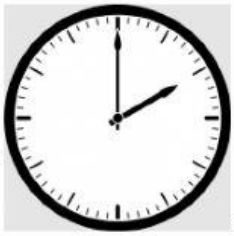

angle:_____

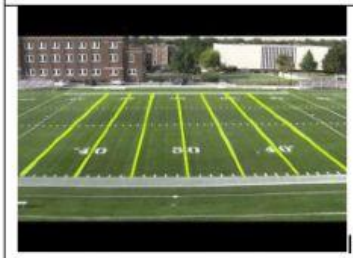

line_____

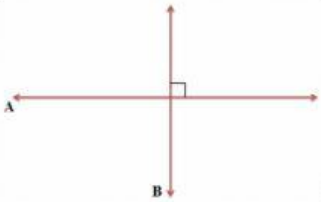

line_____

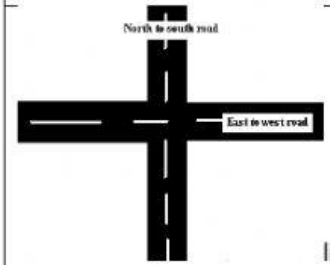

line_____

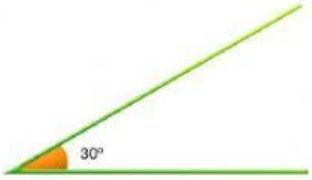

angle_____

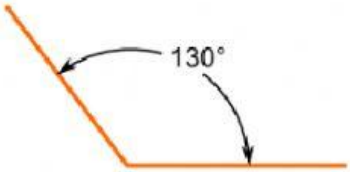

angle_____

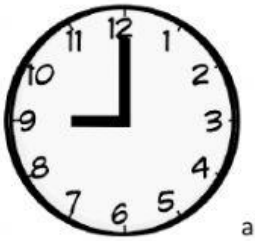

angle_____

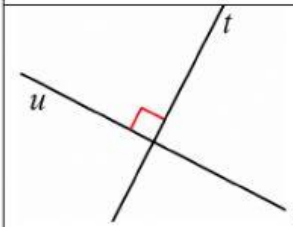

angle_____

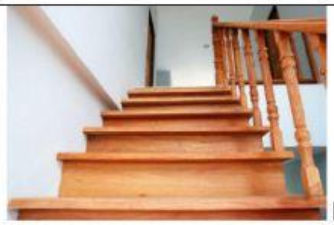

line_____

Word bank:

Acute angle obtuse angle right angle parallel lines perpendicular lines

LIVEWORKSHEETS

Name_____Date_____

Learning target: I can identify angles and lines.

Direction: Use the picture in the picture bank name the following angles and lines

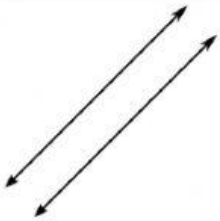	Lines?
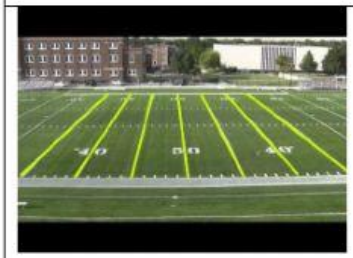	Lines?
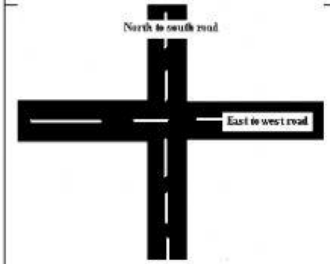	Lines?
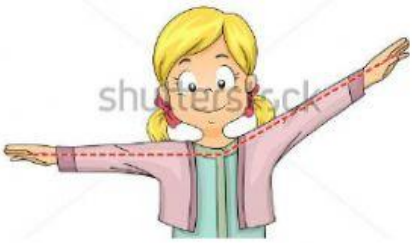	Angle?
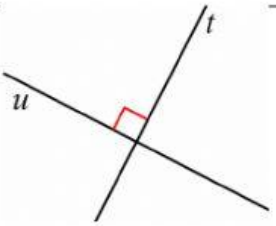	Angle?

LIVEWORKSHEETS

Name_____Date_____

Learning target: I can identify angles and lines.

Direction: Use the picture in the picture bank name the following angles and lines.

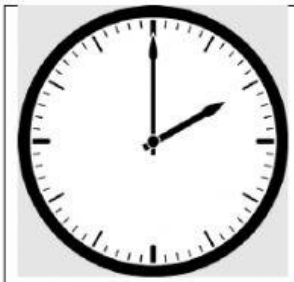	Angle?
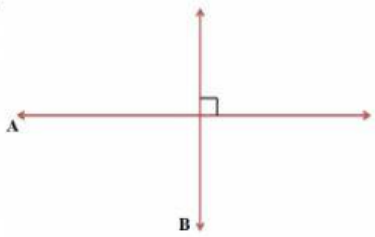	angle?
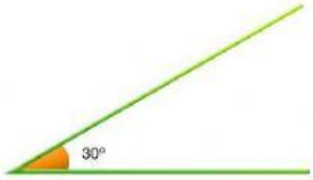	Angle?
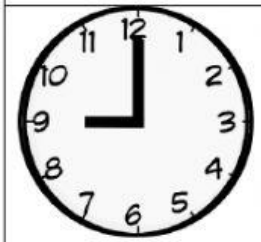	Angle?

LIVEWORKSHEETS

Learning target: I can identify angles and lines.

Direction: Label the following lines or angles with the correct names.

Picture bank

Parallel lines 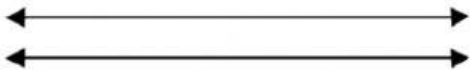	**PERPENDICULAR LINES** 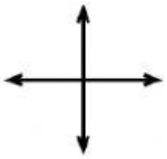
Parallel lines 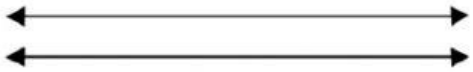	**PERPENDICULAR LINES** 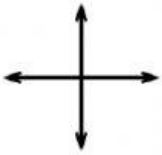
Parallel lines 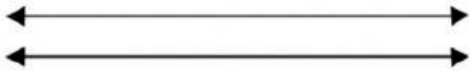	**PERPENDICULAR LINES** 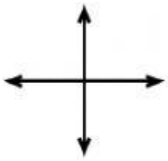
Parallel lines 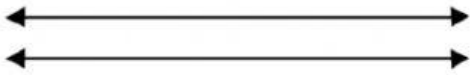	**Perpendicular angle** 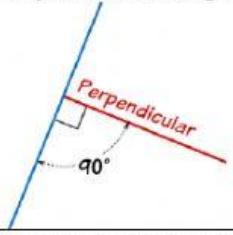
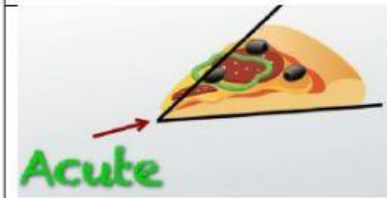 **acute angle**	**Perpendicular angle** 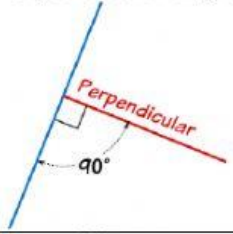
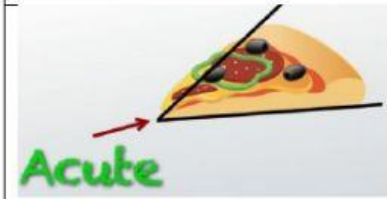	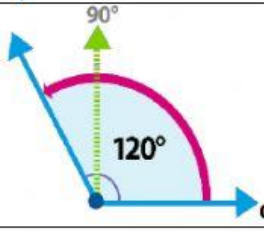 **obtuse angle**

LIVEWORKSHEETS