Name_____Date_____

Learning Target: I can identify parallel and perpendicular lines by labeling

Direction: label the following lines.

Label each pair of lines perpendicular or parallel.

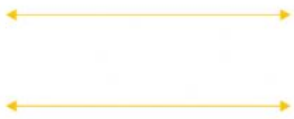

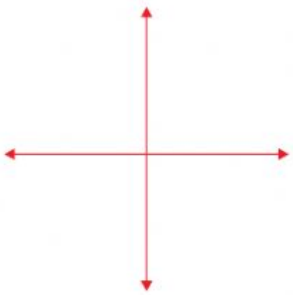

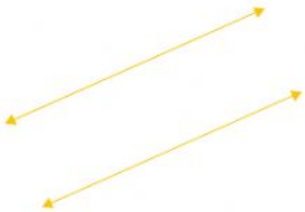

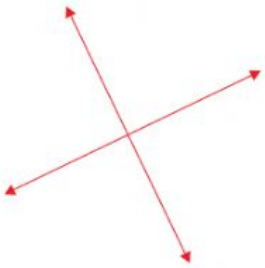

LIVEWORKSHEETS

Name_____Date_____

Learning Target: I can identify parallel and perpendicular lines by labeling

Direction: Label each pair of lines perpendicular or parallel.

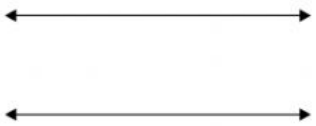	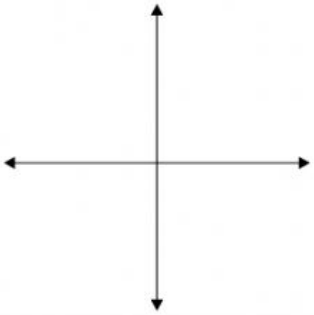
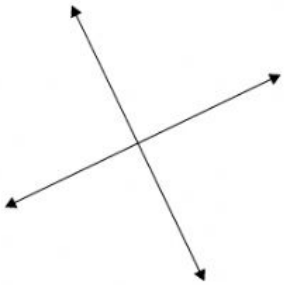	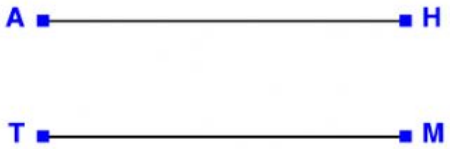
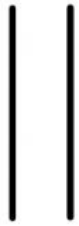	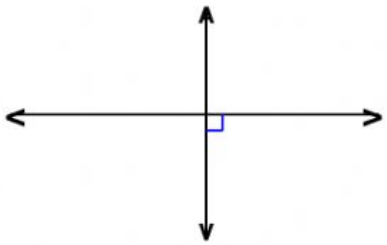
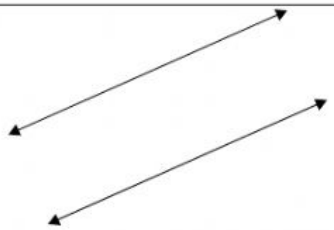	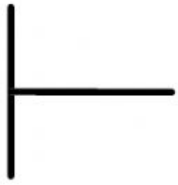
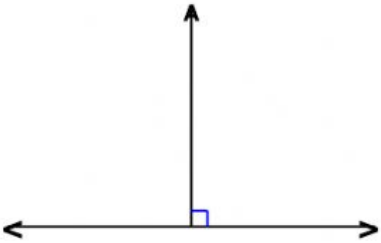	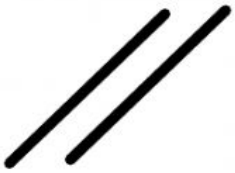

LIVEWORKSHEETS

Name_____Date_____

Learning Target: I can identify parallel and perpendicular lines by labeling

Direction: Label each pair of lines perpendicular or parallel.

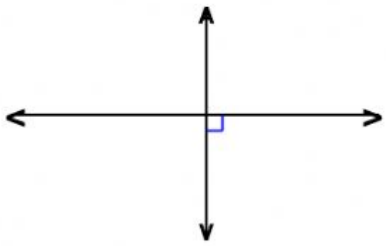	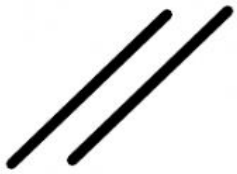
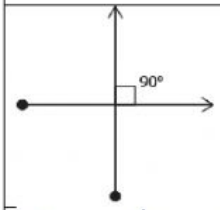 _____	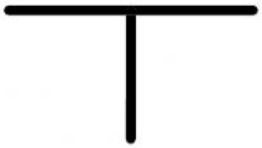 _____
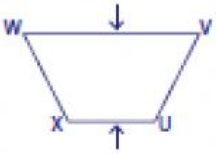 line WV and XU_____	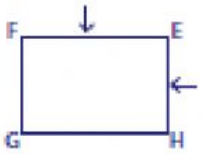 line FE and EH _____
Draw the correct line to complete each set perpendicular	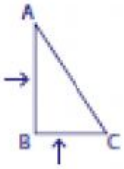 line AB and BC_____
Draw the correct line to complete each set perpendicular	Draw the correct line to complete each set 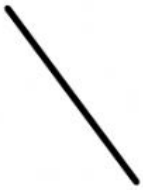 parallel

LIVEWORKSHEETS