Name_____Date_____

Learning Target: I can identify complementary and supplementary angles

Direction: Label the following angles as complementary or supplementary angles. Find the degree of the missing number.

1.

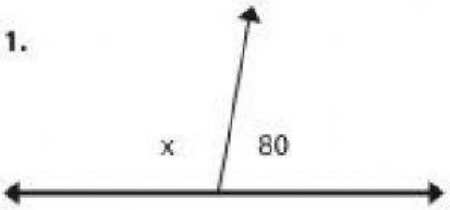

x = 100

180 - 80 = 100

_____

2.

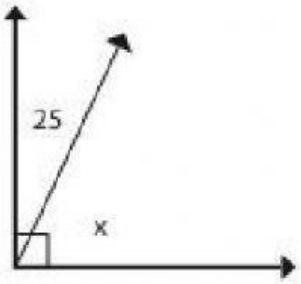

x = _____

_____

3.

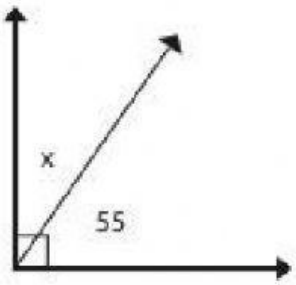

x = _____

_____

4.

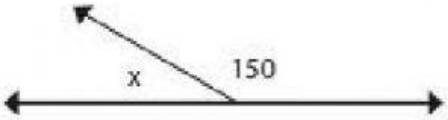

x = _____

_____

5.

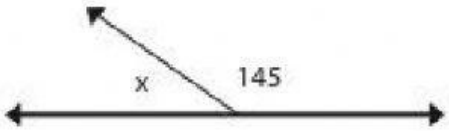

x = _____

_____

6.

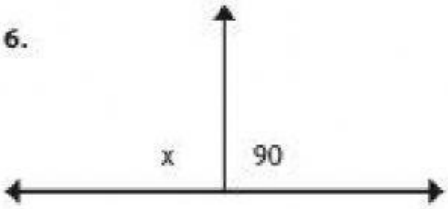

x = _____

_____

LIVEWORKSHEETS

7.

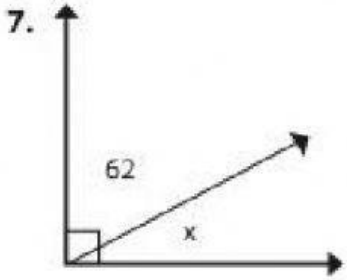

x = _____

_____

8.

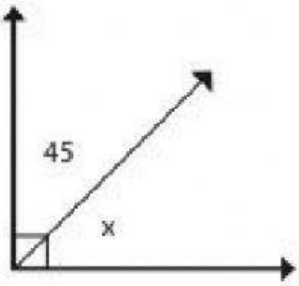

x = _____

_____

9.

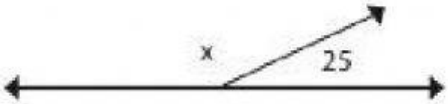

x = _____

_____

10.

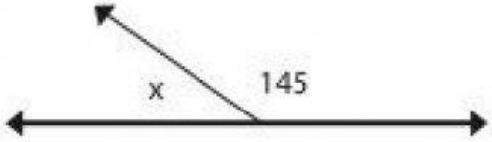

x = _____

_____

LIVEWORKSHEETS

Name_____Date_____

Learning Target: I can identify complementary and supplementary angles

Direction: Label the following angles as **complementary or supplementary angles**.

Type of Angles	Description	Example
Complementary Angles	Angles that add up to 90°	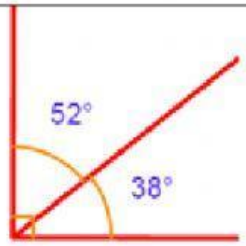
Supplementary Angles	Angles that add up to 180°	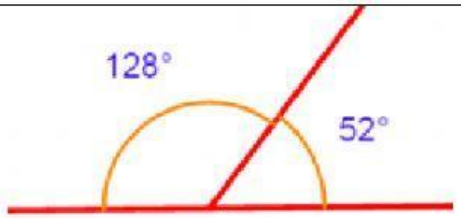

1.

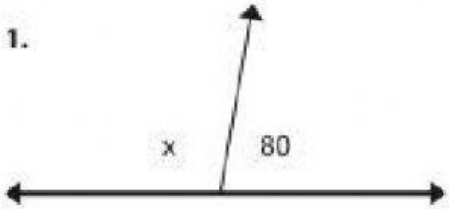

_____

2.

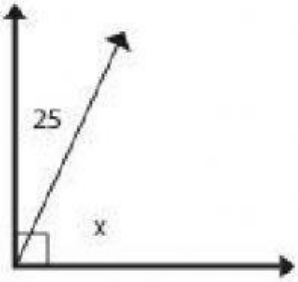

_____

3.

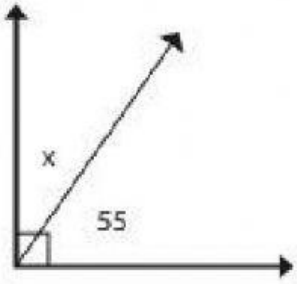

_____

4.

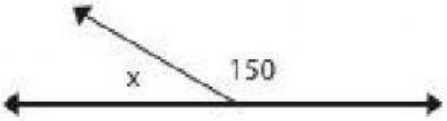

_____

LIVEWORKSHEETS

5.

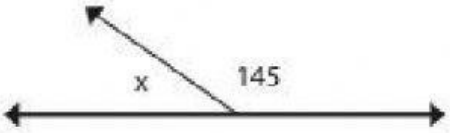

_____

6.

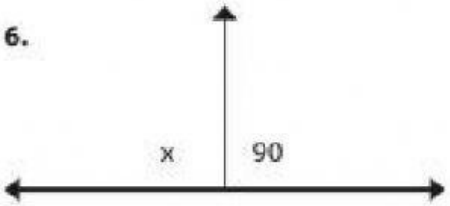

_____

7.

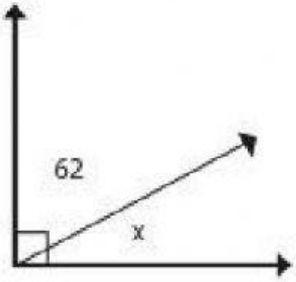

_____

8.

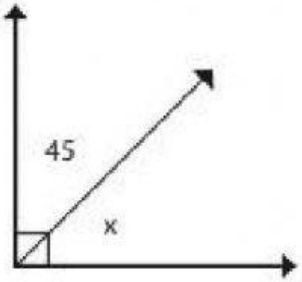

_____

9.

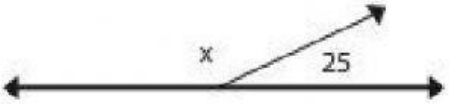

_____

10.

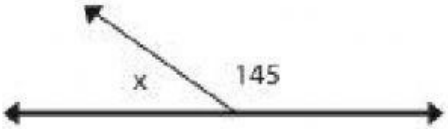

_____

LIVEWORKSHEETS

Name_____Date_____

Learning Target: I can identify complementary and supplementary angles

Direction: Mark the following angles as **complementary or supplementary angles**.

Type of Angles	Description	Example
Complementary Angles	Angles that add up to 90°	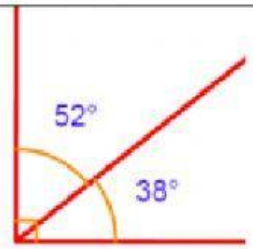
Supplementary Angles	Angles that add up to 180°	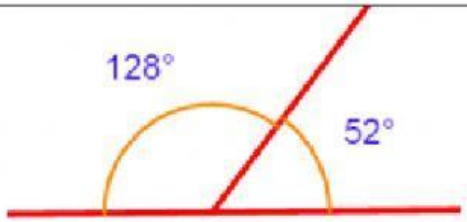

1.

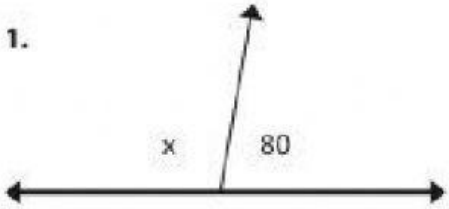

complementary **supplementary**

2.

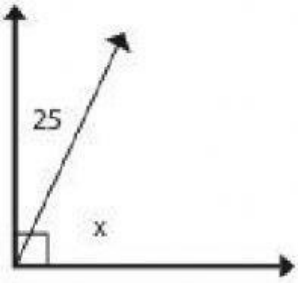

complementary **supplementary**

3.

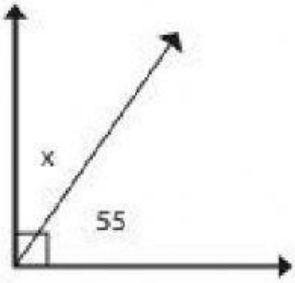

complementary **supplementary**

4.

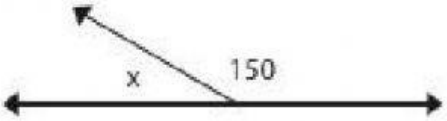

complementary **supplementary**

LIVEWORKSHEETS

5.

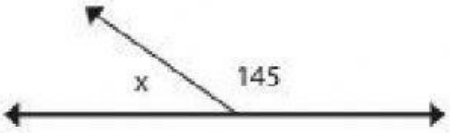

complementary **supplementary**

6.

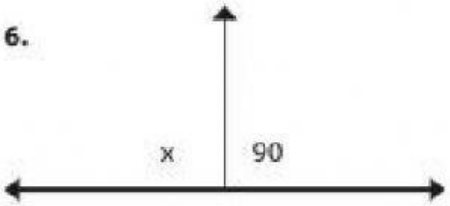

complementary **supplementary**

7.

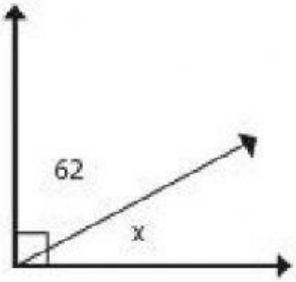

complementary **supplementary**

8.

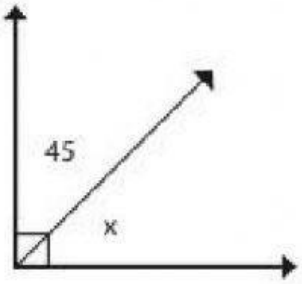

complementary **supplementary**

9.

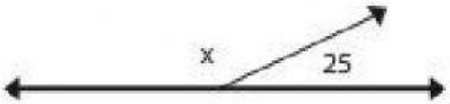

complementary **supplementary**

10.

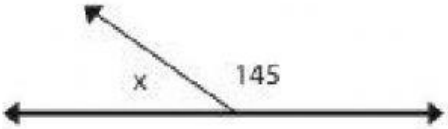

complementary **supplementary**

LIVEWORKSHEETS

LIVEWORKSHEETS