Directions: Identify the NAME and the BEAT of the following musical notes.

	NOTE	NAME	BEAT
1.	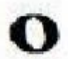	_____	_____
2.	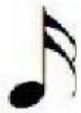	_____	_____
3.	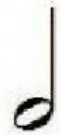	_____	_____
4.	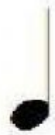	_____	_____
5.	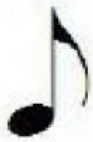	_____	_____
6.	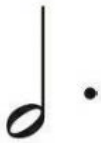	_____	_____