Answer all the questions.

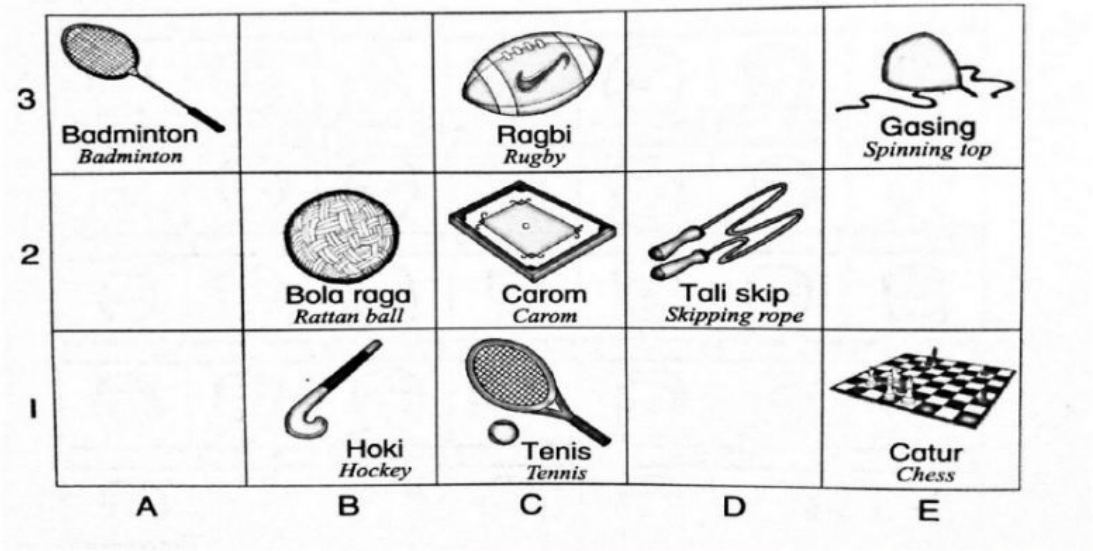

The picture shows the location of sports equipment.

1. Name two equipment in row 2.

2. Name the equipment at column C, row 3

3. Name the equipment at

a) D2

b) E3

c) A3

d) C1

4. Chess is at

5. Name the equipment at B1

6. Name the equipment at C2