Area

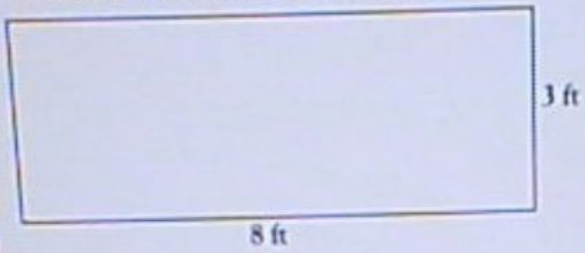

Write the area of this shape in the answer box.

$3 \times 8 = 24$

$24\ ft^2$

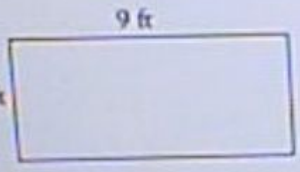

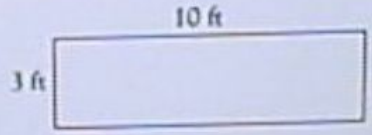

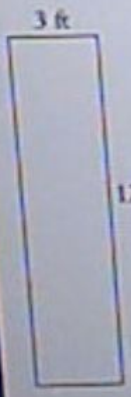

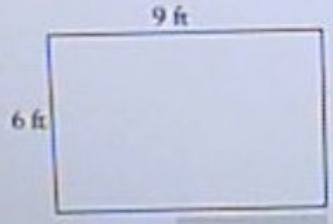

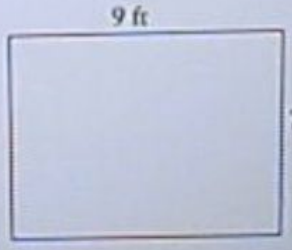

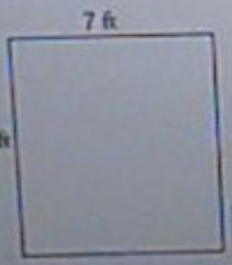

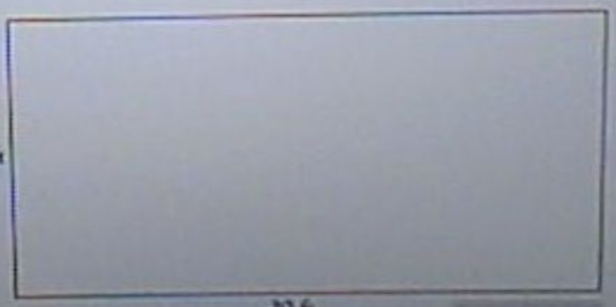

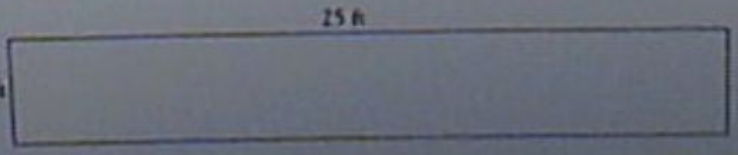

Write the area of each shape in the answer box.

© Dorling Kindersley Limited [2010]

SCHOOLS