SANTOS, 2 DE DEZEMBRO DE 2020.

NOME: GABRIELA

Conte as figuras e faça as operações, conforme o exemplo.

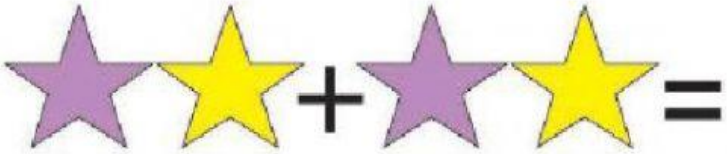

4

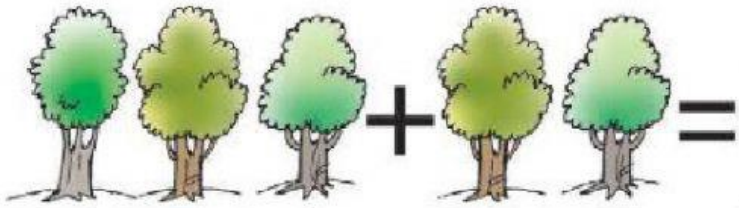

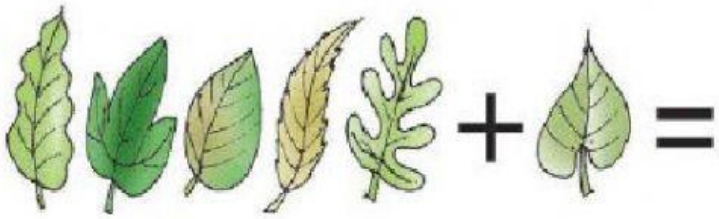

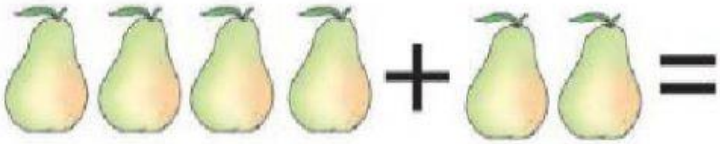

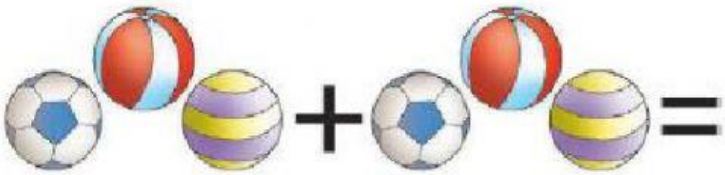