VAMOS CONTAR OS OBJETOS

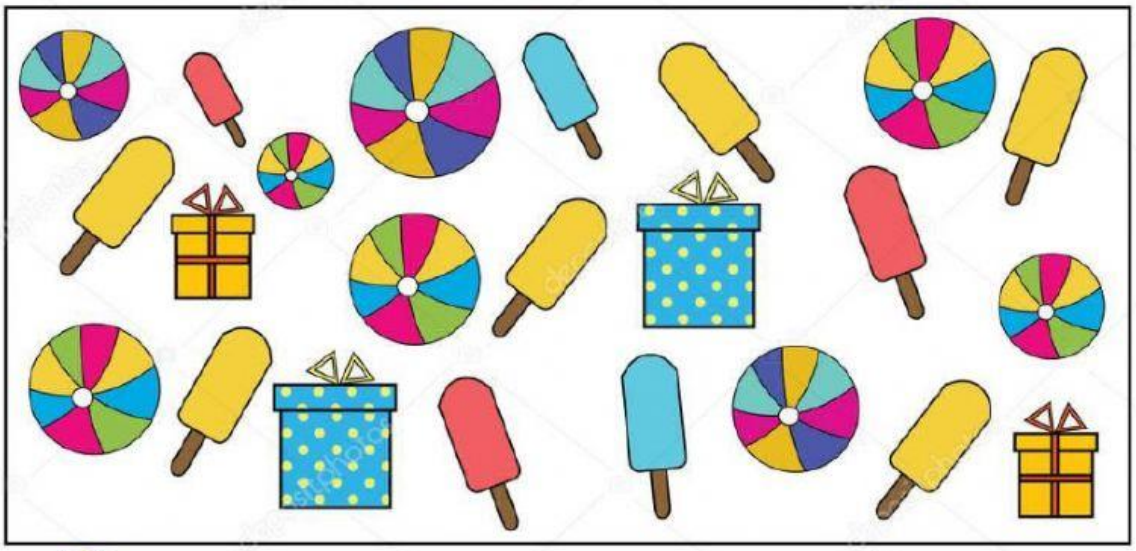

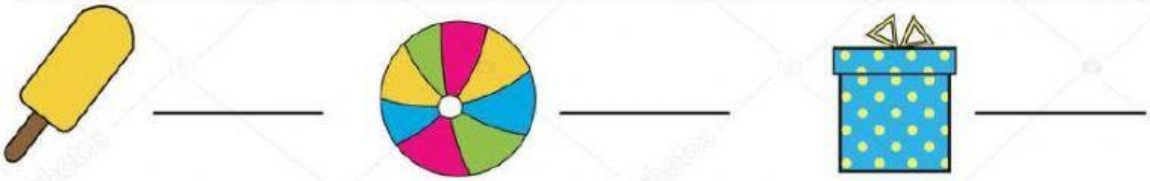

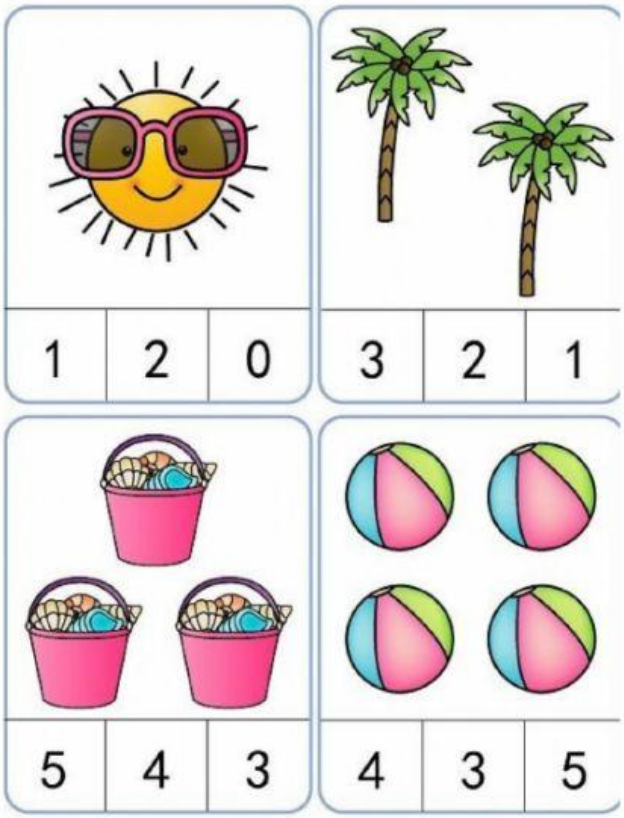

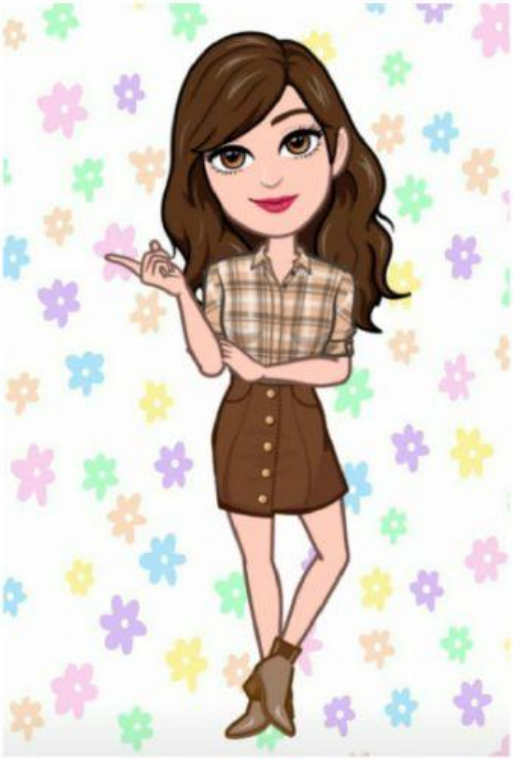

11 4 8