Shapes_ Exercise 1

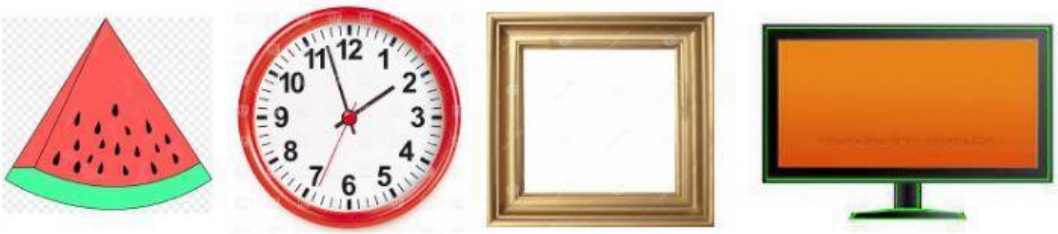

Directions: Identify and place the shape on the correct matching shape

circle	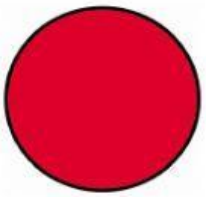	
triangle	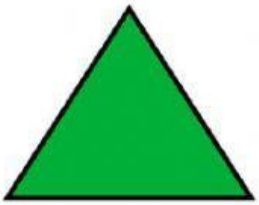	
square	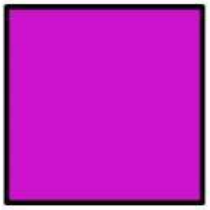	
rectangle	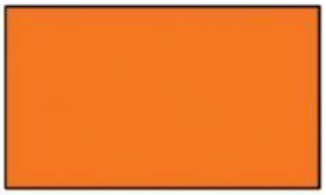	

Cikgu Awin2020