Revision 1

Diagram below shows the common apparatus in the laboratory. State the name of the apparatus and their functions. Drag and drop your answer inside the box below.

Test tube

Burette

To hold small amounts of chemicals

Round bottom flask

To measure volume of liquid

Boiling tube

To hold larger amounts of chemicals

Measuring cylinder

Wire gauze

To spread heat evenly during heating

Filter funnel

Tripod stand

To support apparatus during heating

To heat small amounts of chemicals

To filter or separate insoluble solids from mixtures

Conical flask

Beakers

To measure volume of Liquid accurately

No.	Apparatus	Name	Function
1.	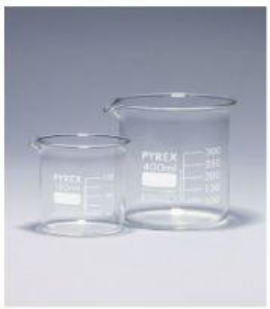		
2.	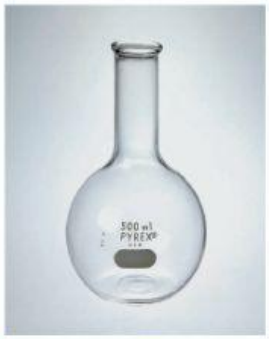		
3.	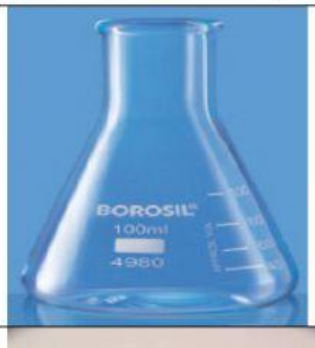		
4.	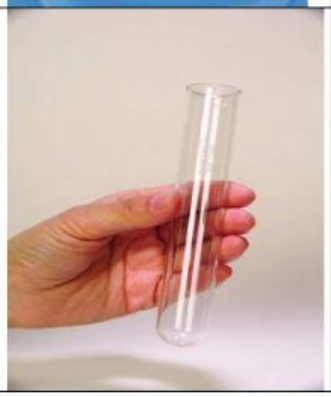		

5.	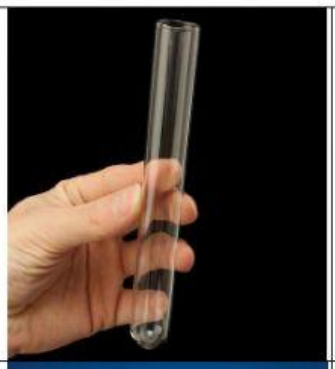		
6.	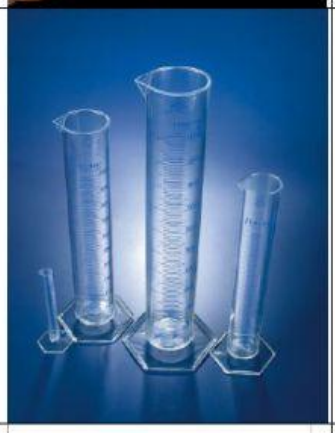		
7.	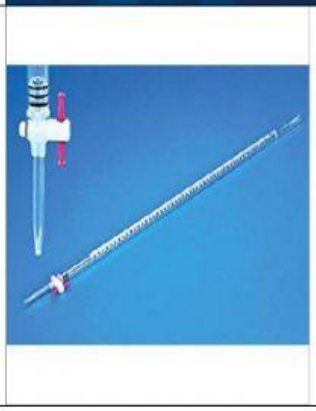		
8.	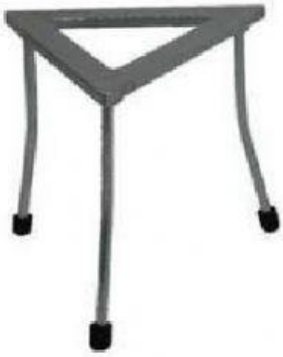		

9.	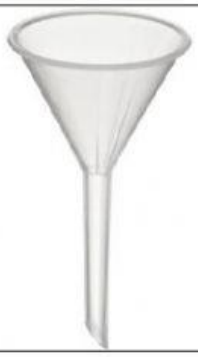		
10.	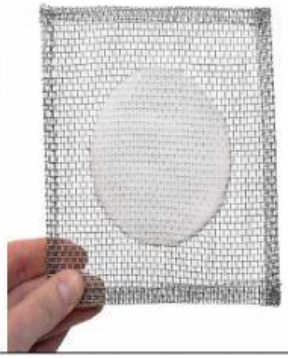		