Activity 3

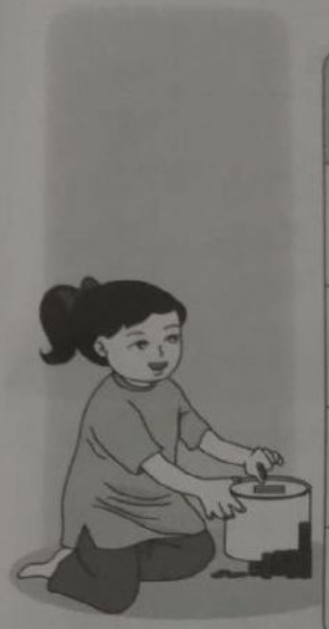

Complete the table below and answer the questions.

Aini's Money

Coin	Tally	Number of coins
	卌 |||	
	卌 卌	
	卌	
	卌 卌 ||||	

a There are ☐ in her money box.

b The number of is ☐.

c The number of ☐ sen coin is the most.

d The number of ☐ sen coin is the least.

e There are ☐ types of coins in Aini's money box.