Farmers Market

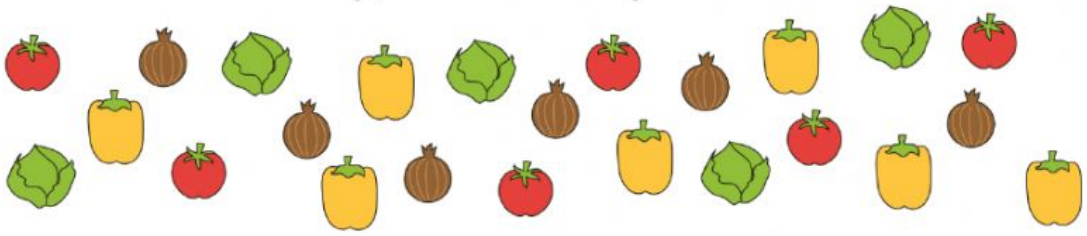

Help the farmer record how many vegetables he grew in the table below. First count how many of each type of vegetable he has and mark it in the table. Then write it in number form. Finally, answer the questions.

Type of vegetable	Number	Tally Marks
Cabbage		
Tomato		
Bell pepper		
Onion		

1. What vegetable does the farmer have the fewest of?

2. What vegetables does he have the most of?

3. How many vegetables does the farmer have in total?