SHAPES AND COLORS

	SQUARE	TRIANGLE	CIRCLE
BLUE			
YELLOW			
RED			

SHAPES

1.

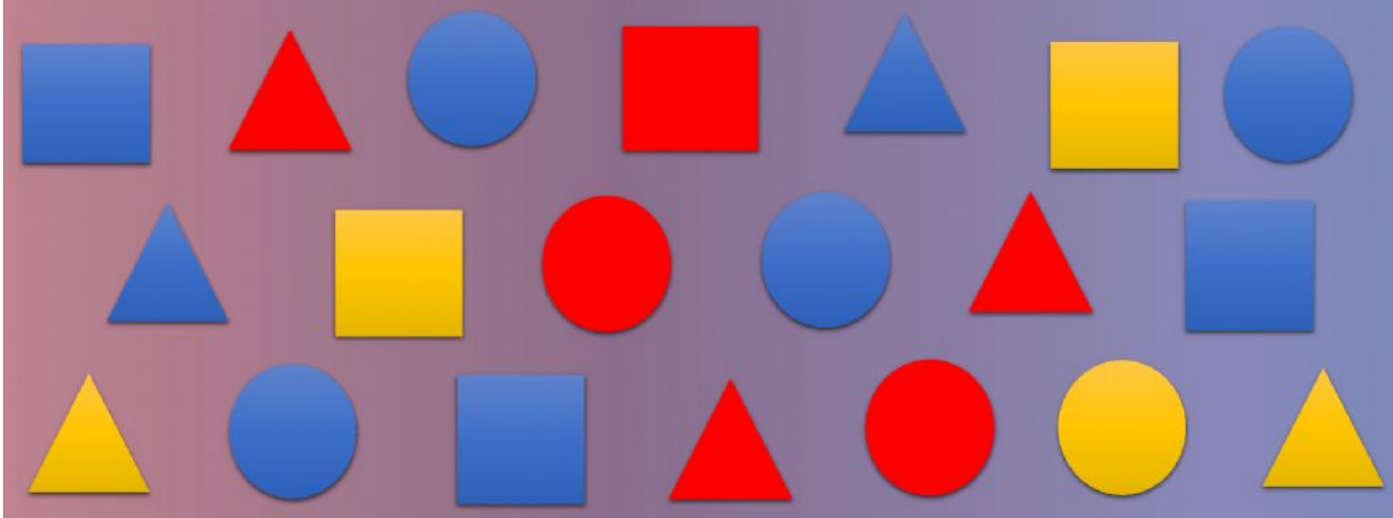

Select the Triangles (▲) and then answer the question below.

2.How many Triangles(▲) are there? _____

SHAPES

1.

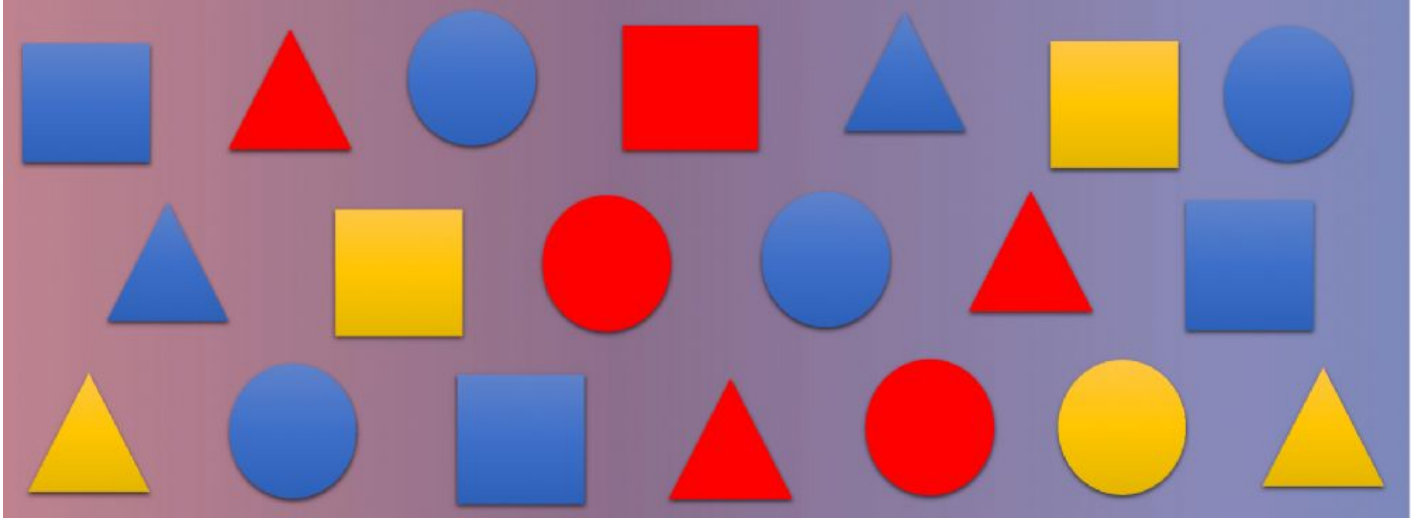

Select the Squares (■) and then answer the question below.

2.How many Squares (■) are there? _____

SHAPES

1.

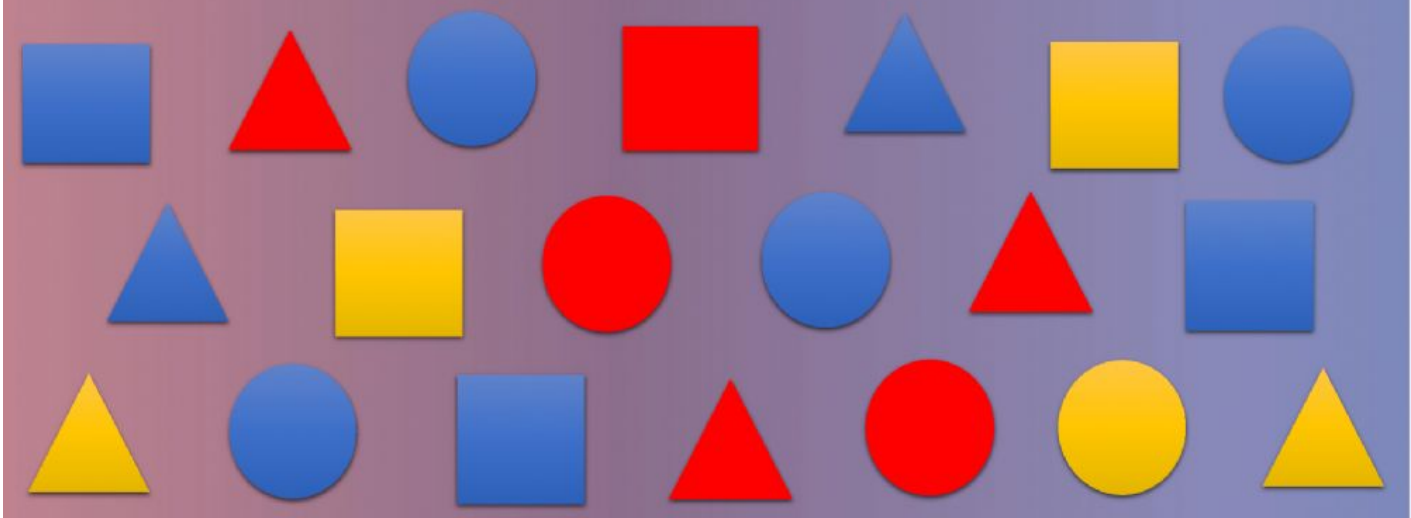

Select the Circle (●) and then answer the question below.

2.How many Circle (●) are there? _____

SHAPES

1.

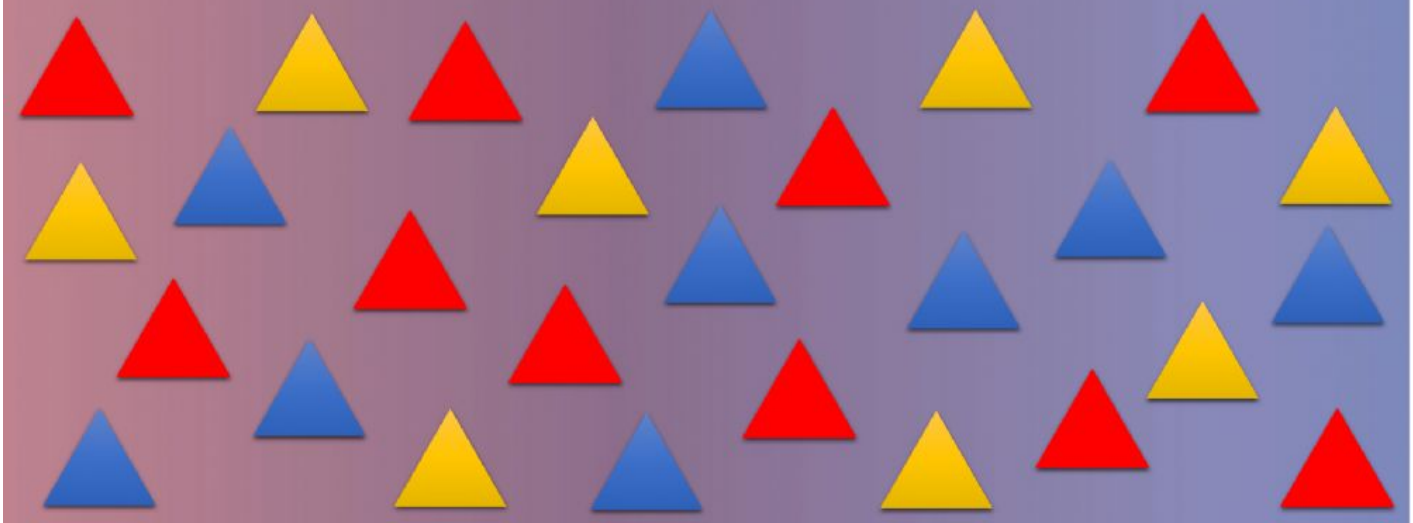

Select the Blue Triangles (▲) and then answer the question below.

2.How many BlueTriangles (▲) are there? _____

SHAPES

1.

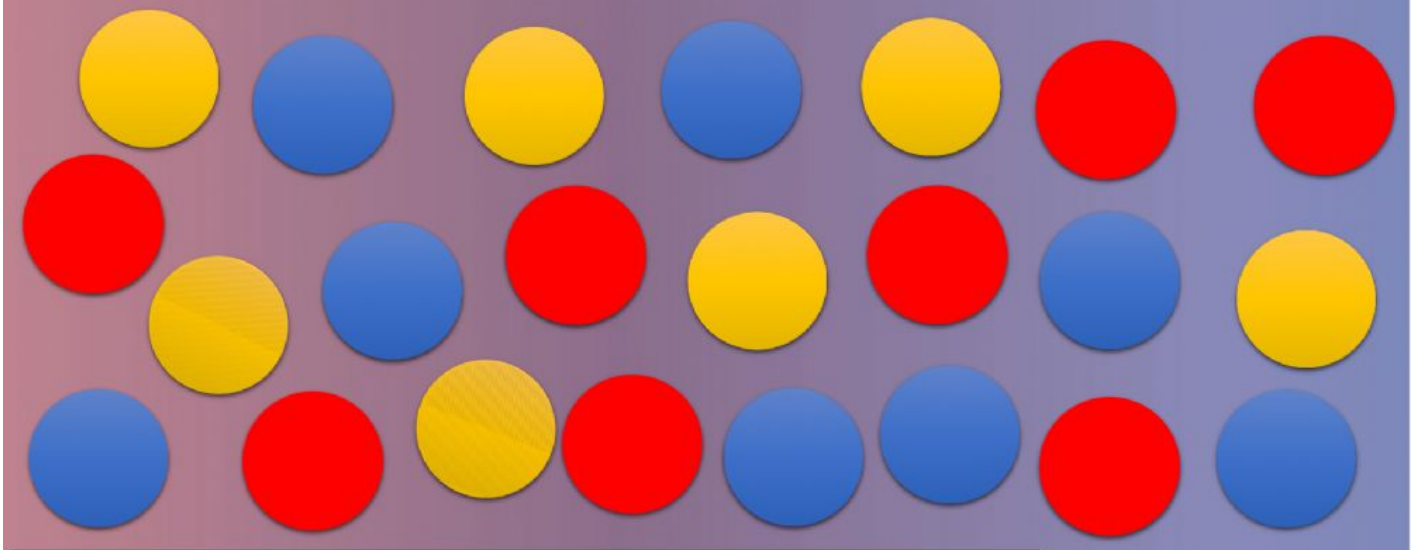

Select the Red Circle (●) and then answer the question below.

2.How many Red Circles (●) are there? _____

SHAPES

1.

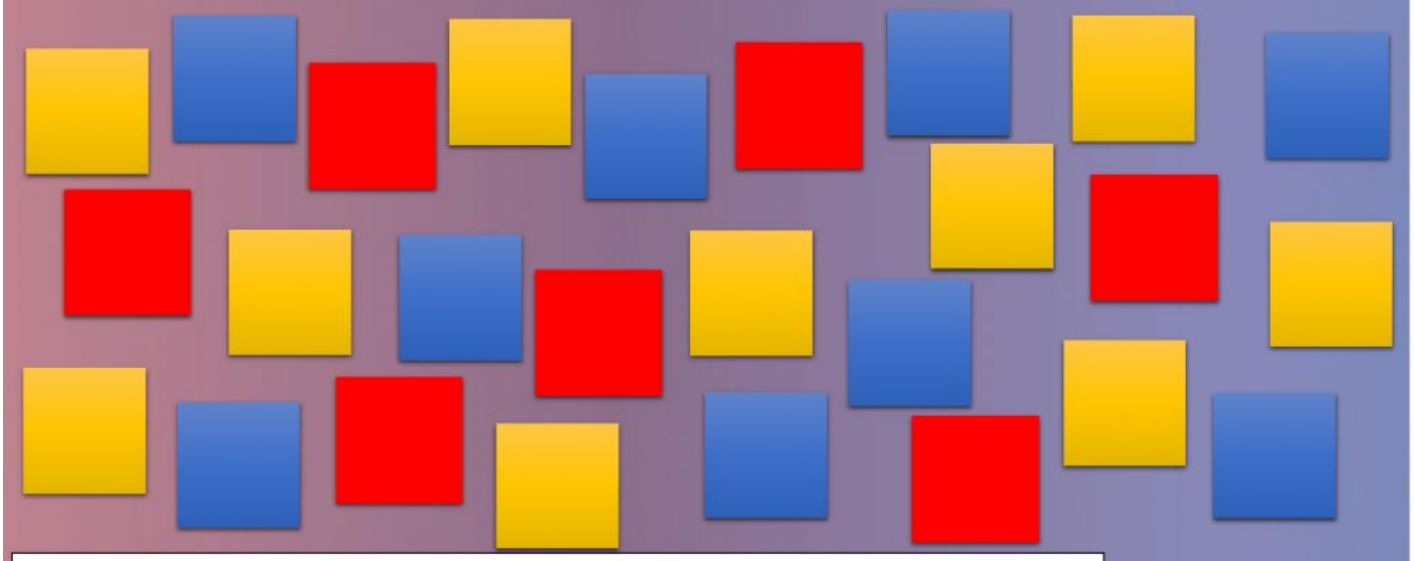

Select the Yellow Squares ( ) and then answer the question below.

2.How many Yellow Squares ( ) are there? _____