Name: _____

Answer the questions.

Favourite Fruits

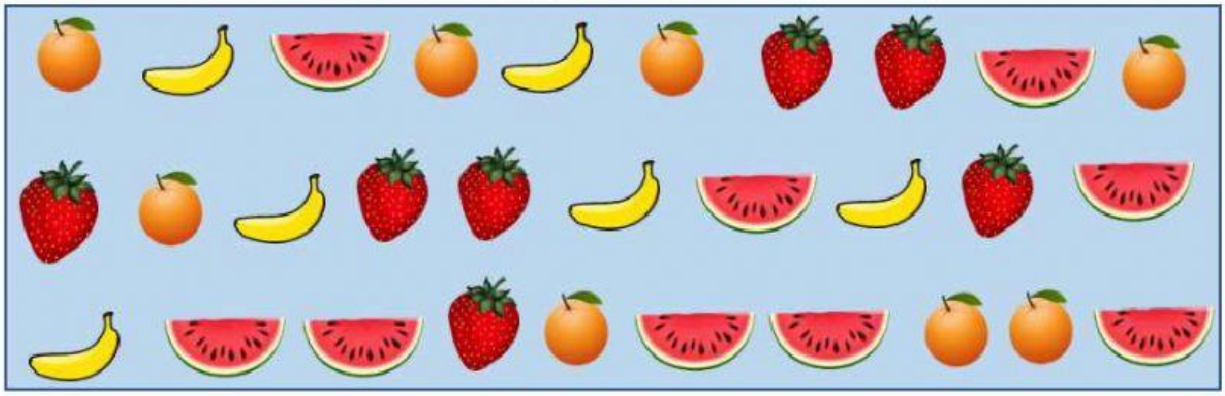

Fruits	Tally	Number of pupils
Orange	卌 |||	8
Banana	卌 |	6
Watermelon	卌 ||||	9
Strawberry	卌 ||	7

a) There are [ ] pupils like .

b) There are [ ] pupils like .

c) There are [ ] pupils like .

d) There are [ ] pupils like .

e) The most favourite fruits is [ ] .