1.

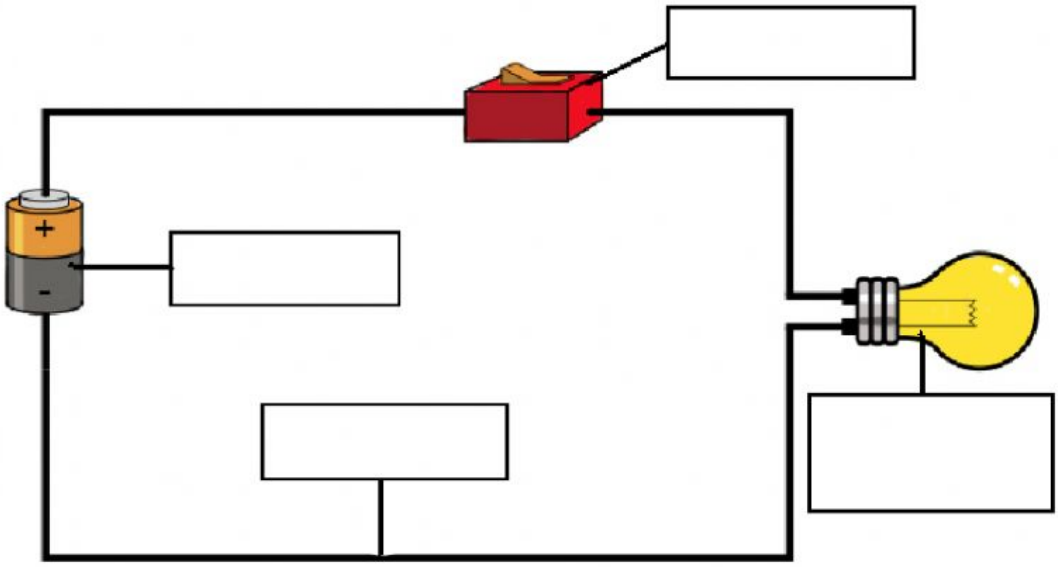

Label the parts of a circuit below. (4 marks)

Light bulb	Wire	Switch	Battery

2. Name the battery-operated appliances below. (6 marks)

a) 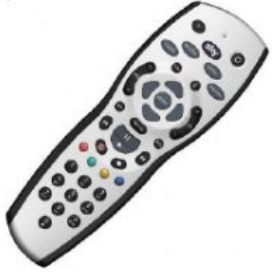	b) 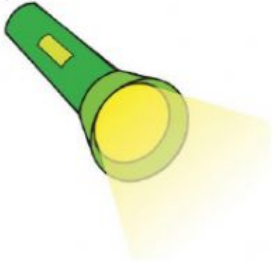	c) 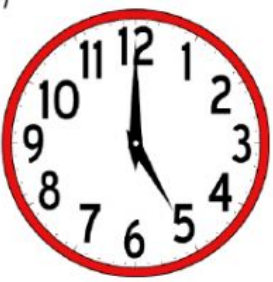

d) 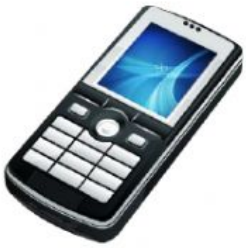	e) 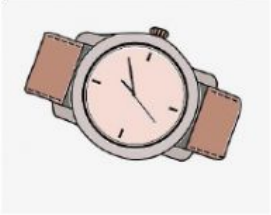	f) 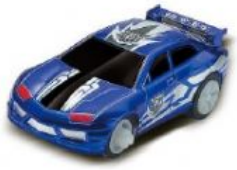

watch	handphone	toy car
remote	clock	torchlight