KV SECL DHANPURI

NAME-..... CLASS-..... SUBJECT-MATHEMATICS

HOW MANY SIDES?

Qus1. How many sides on each shape and press the correct answer below.

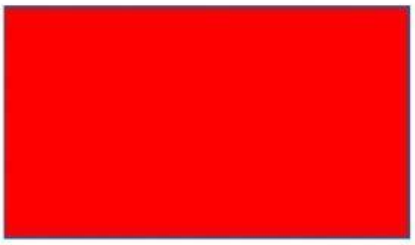

5 4 3

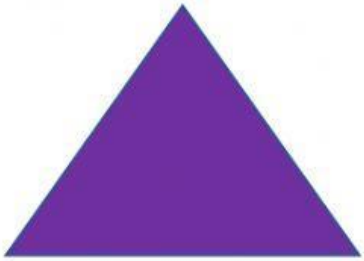

2 4 3

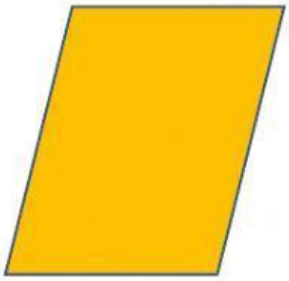

4 5 6

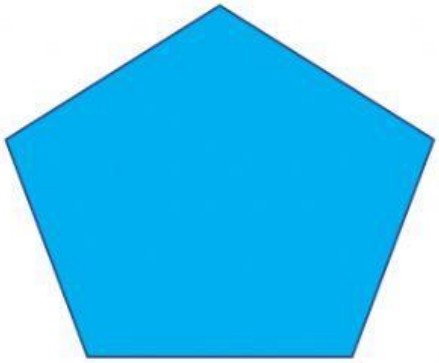

5 3 2

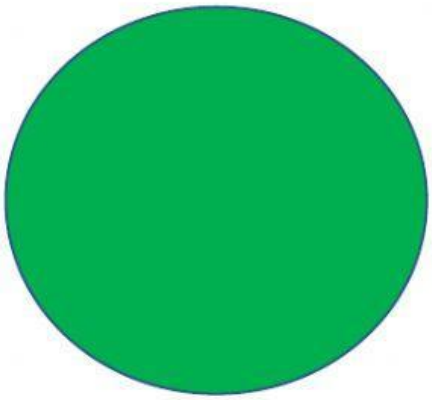

4 0 3

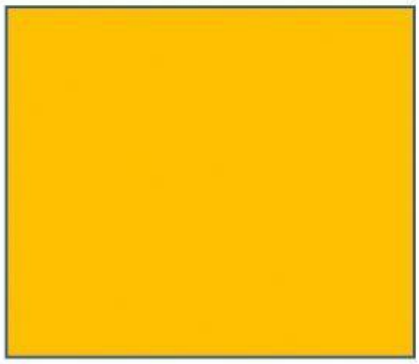

2 4 5

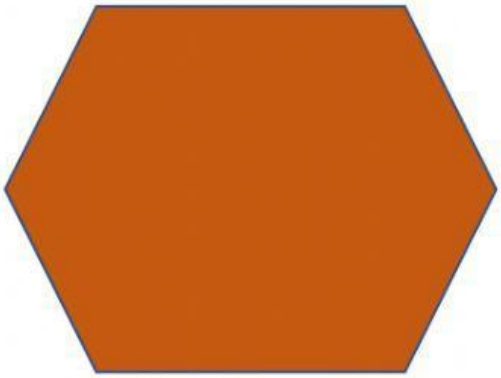

6 5 4