IDENTIFY 3-D BASIC SHAPES

Activity 1

Write the numbers of basic shapes for each 3-D shape.

a

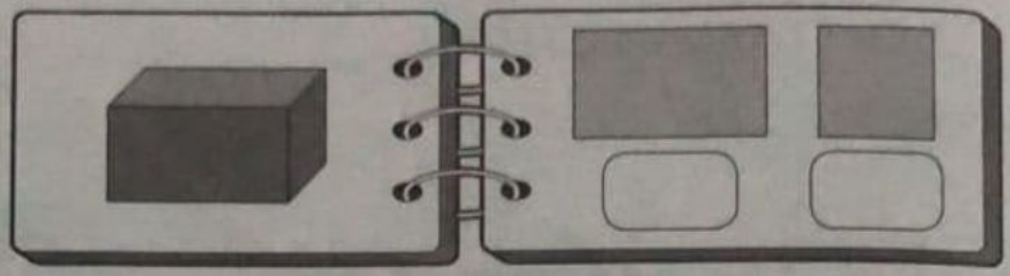

b

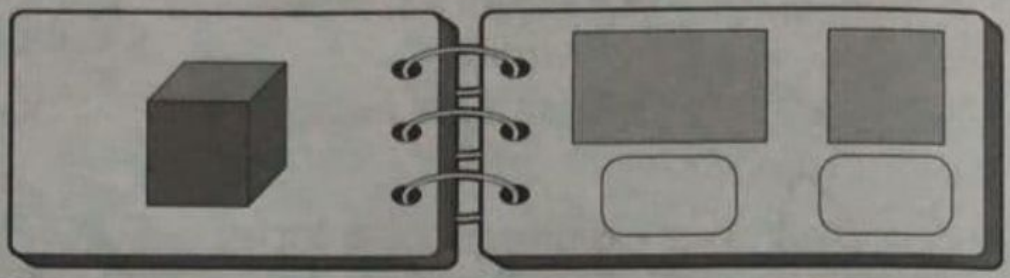

c

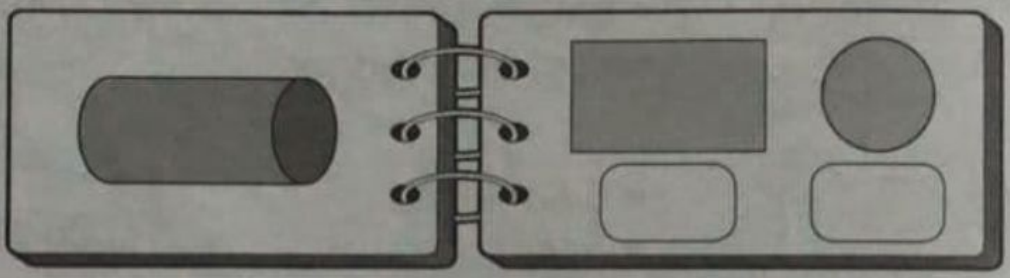

d

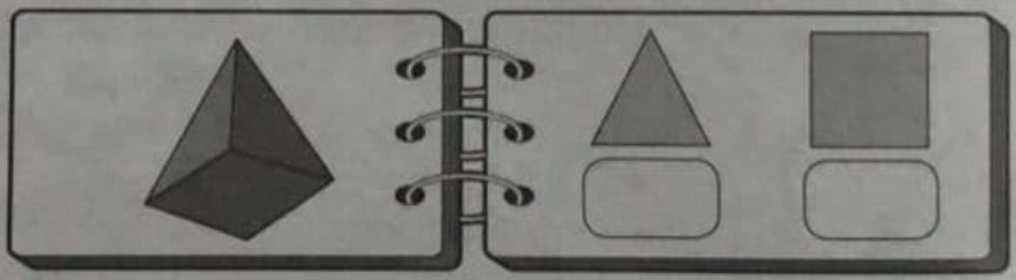

e

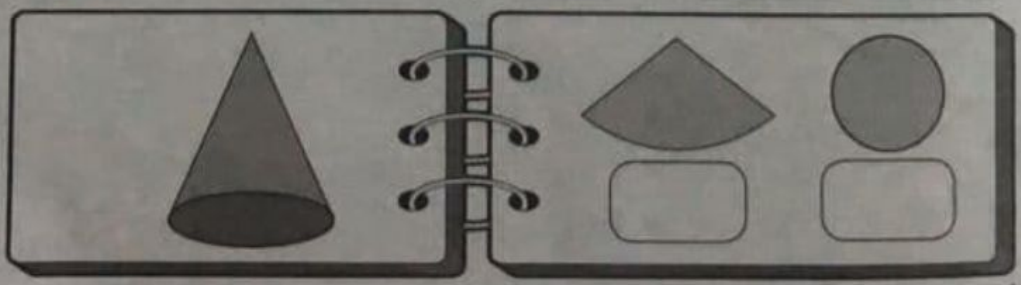

Very good Good Try again