Infant 1N

Mathematics Monthly Test

Questions	Answers
1. What number comes after 2?	
2. Can each bear get a bowl? 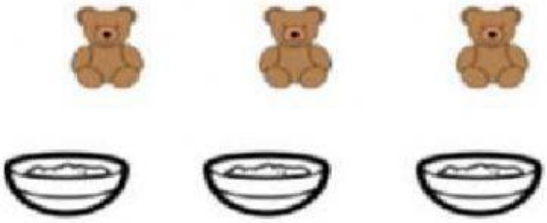	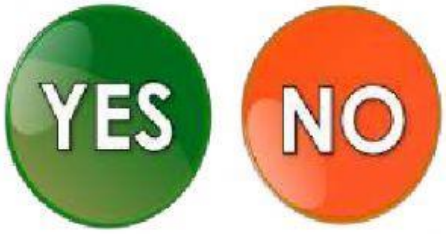
3. Draw lines to match the words to the correct group. 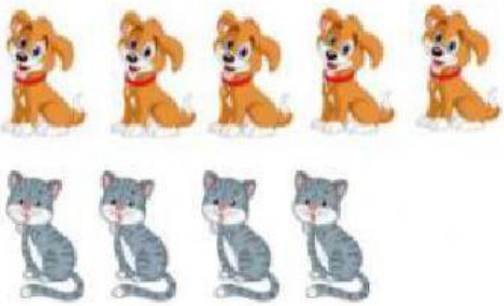	Less more
4. Spell the number 1	
5. What solid shape has 6 square faces? 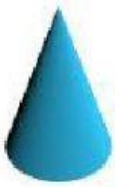 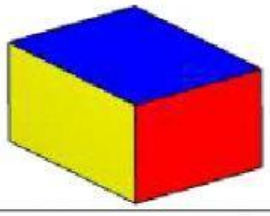 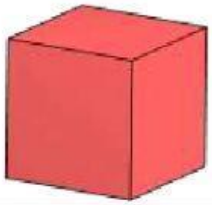	

6.

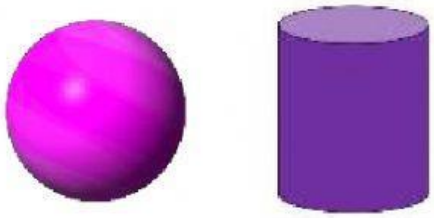

Which shape can roll, stack and slide?

7.

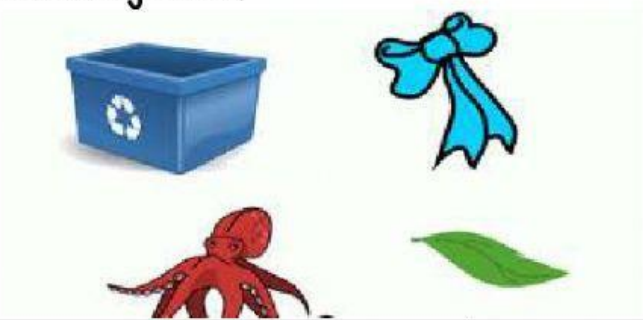

9. Choose all blue objects.

8.

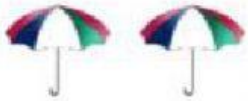

Count and Write the number.

9.

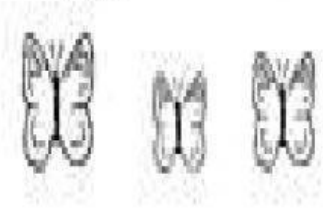

Choose the small butterfly.

10.

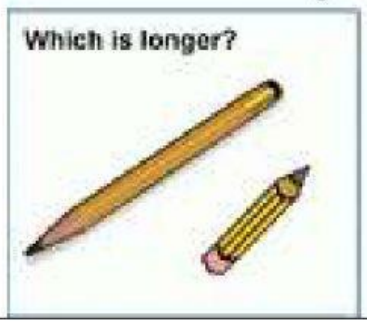

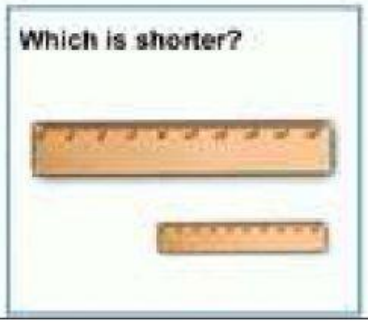

Select the correct object.