NAMA : .....

HARI | TARIKH

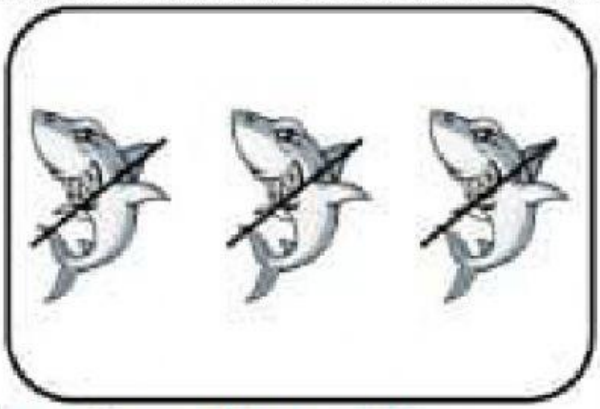

Lengkapkan dan tulis ayat matematik.

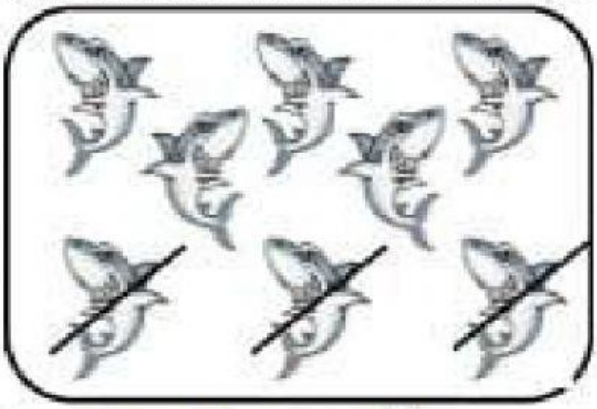

Ayat matematik

☐ – ☐ = ☐

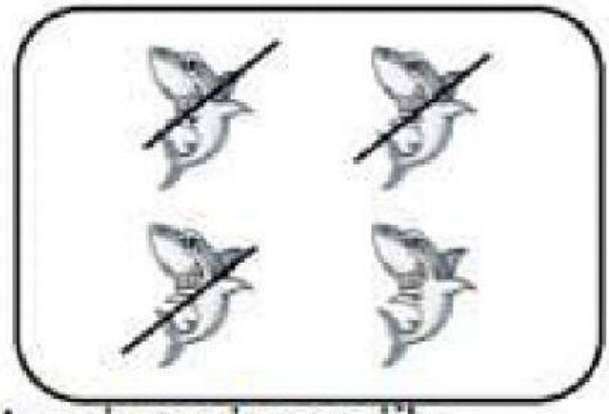

Ayat matematik

☐ – ☐ = ☐

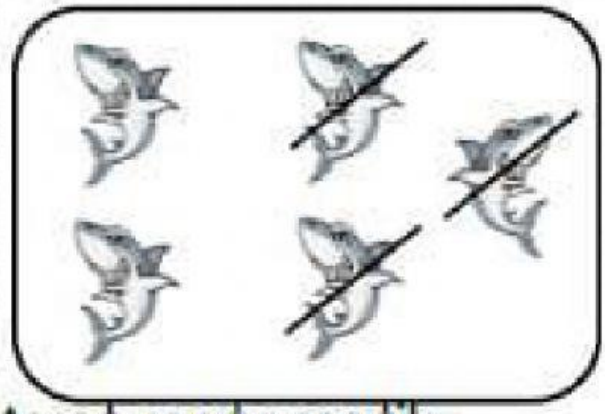

Ayat matematik

☐ – ☐ = ☐

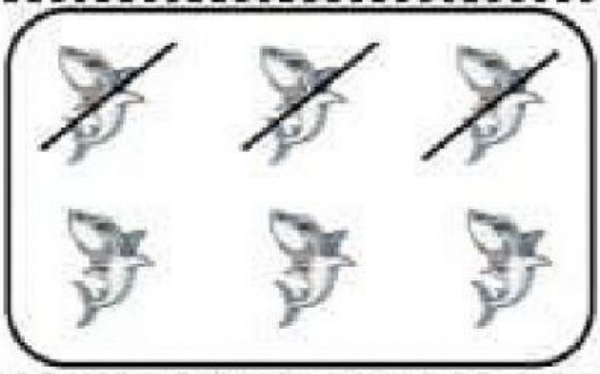

Ayat matematik

☐ – ☐ = ☐

Ayat matematik

☐ – ☐ = ☐