Choose the correct answer

Which is longer?

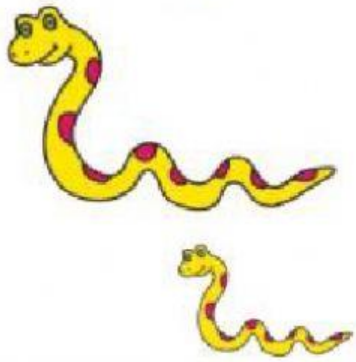

Which is shorter?

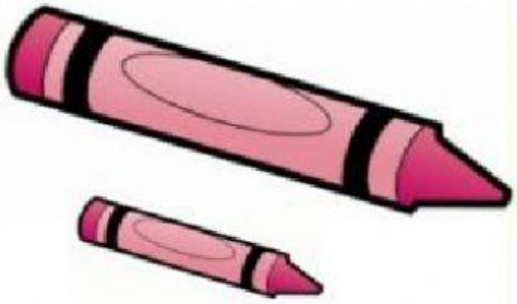

Which is longer?

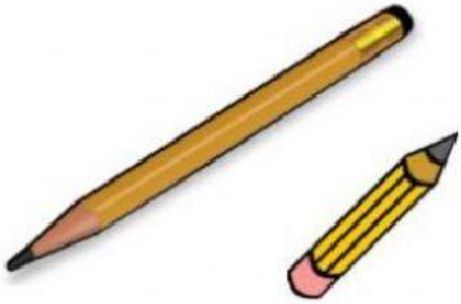

Which is shorter?

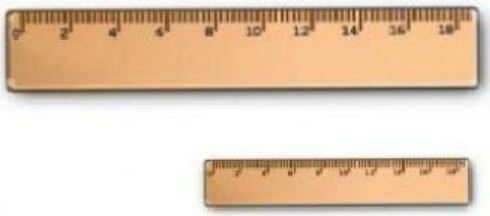

Which is bigger?

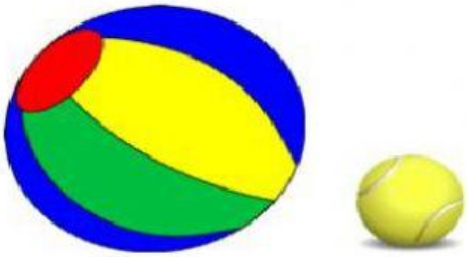

Which is smaller?

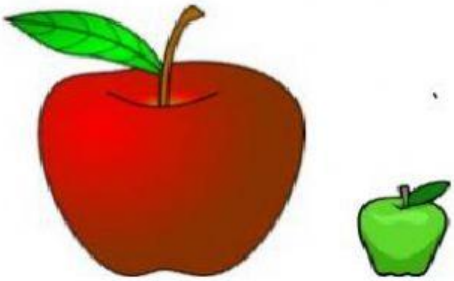

Which is smaller?

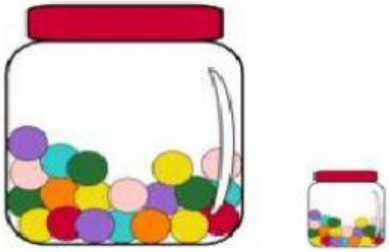

Which is bigger?

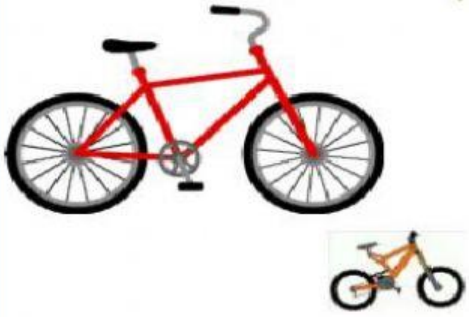