Weekly Test – Science

Choose the correct answer below for each question.

1. A force is a _____
   a) Movement
   b) Scream
   c) Push or pull

2. Energy is _____
   a) The ability to do work
   b) A drink
   c) Jumping

3. Select either **push** or **pull** for each picture below:

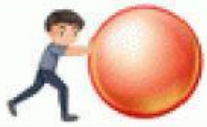	push	pull
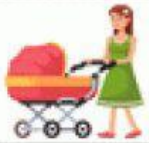	push	pull
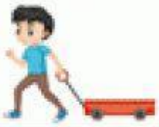	push	pull
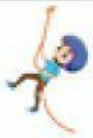	push	pull
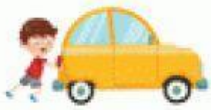	push	pull

4. Choose the picture that does not belong for each type of Energy.

SOUND ENERGY	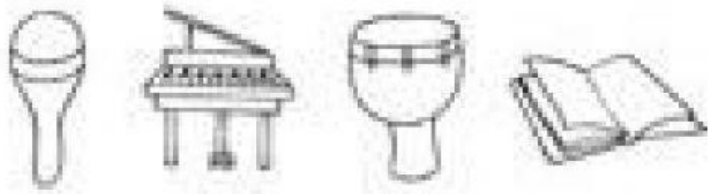
LIGHT ENERGY	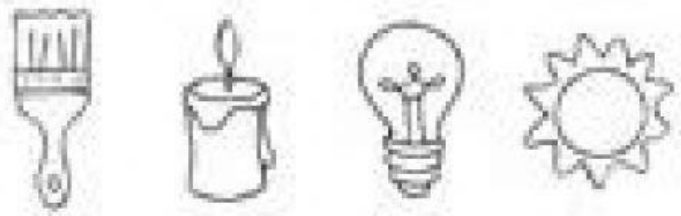
HEAT ENERGY	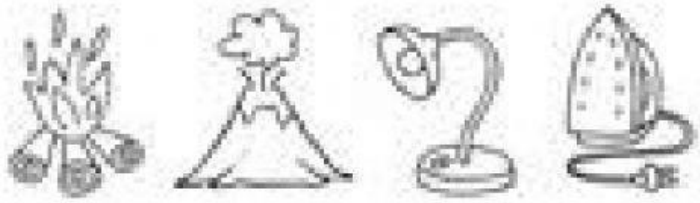

5. The _____ is the main source of energy on Earth.