Thursday 29th. October, 2020
Mathematics
Fractions

Activity 1

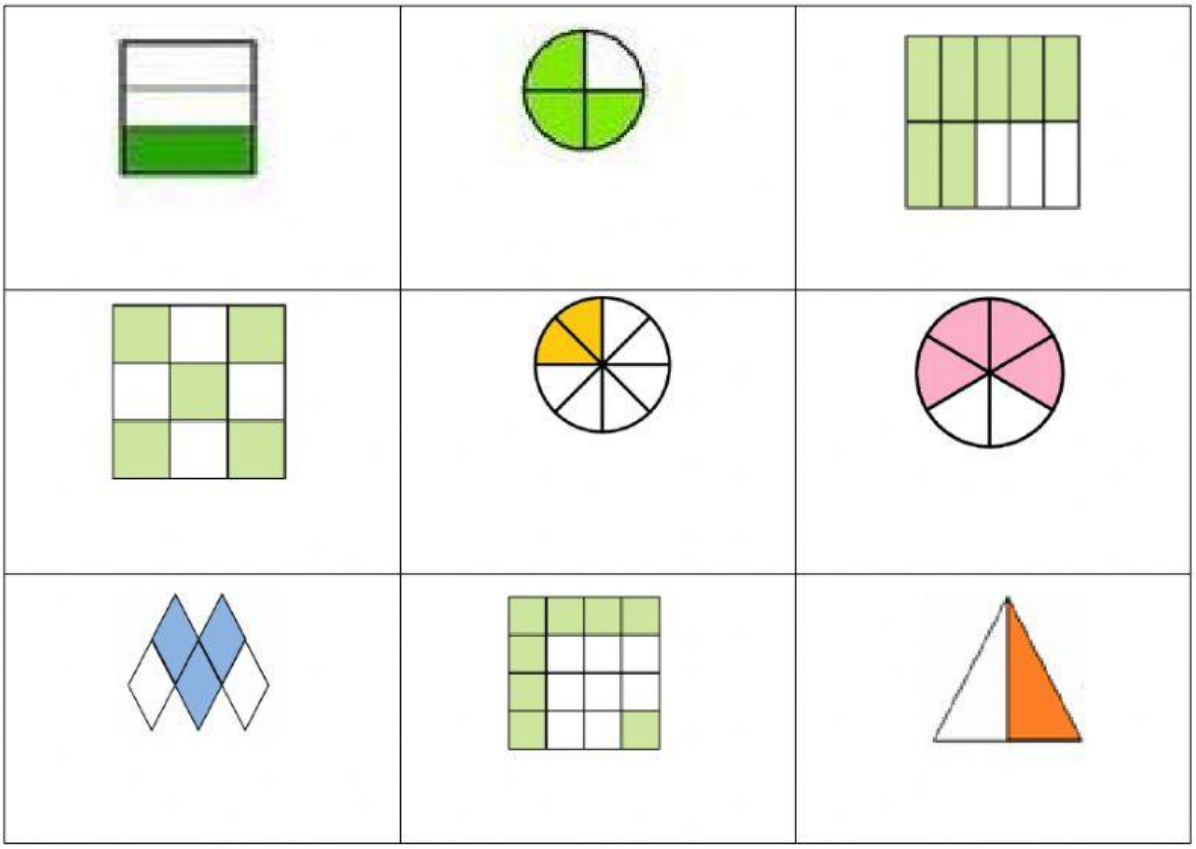

What fraction of each figure is shaded?

Activity 2

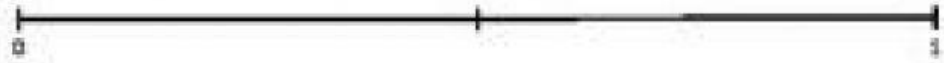

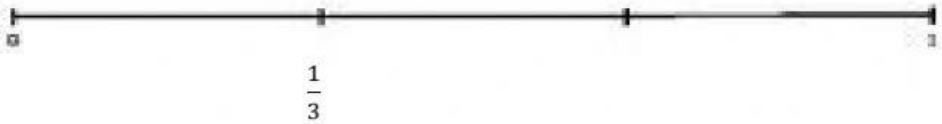

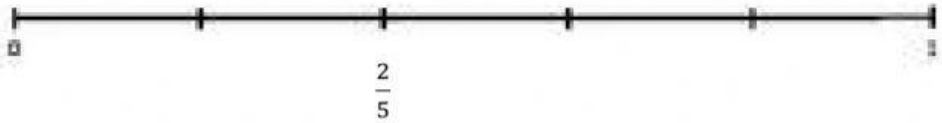

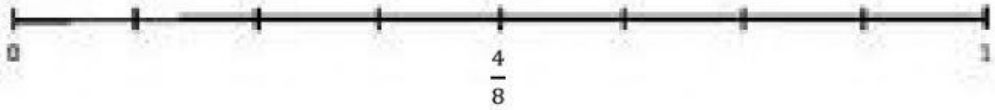

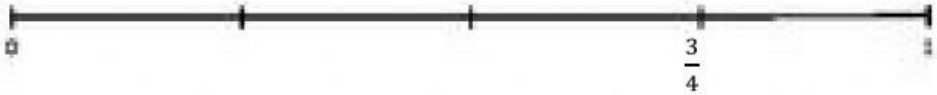

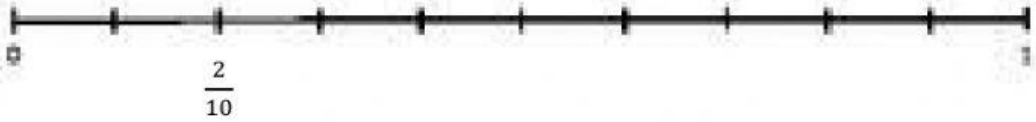

Write in the missing fractions in the number line below.

Activity 3

Write the fraction and word name for the part of the set that is circled.

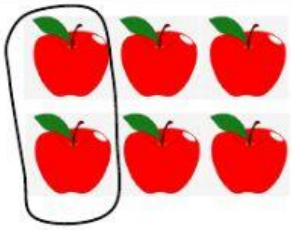	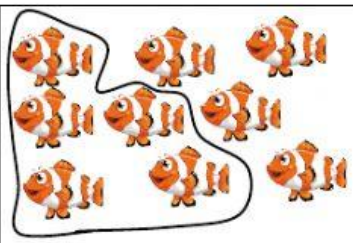	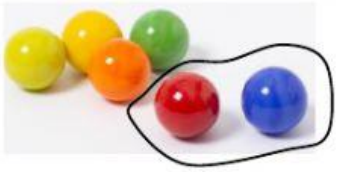
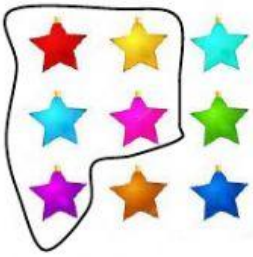	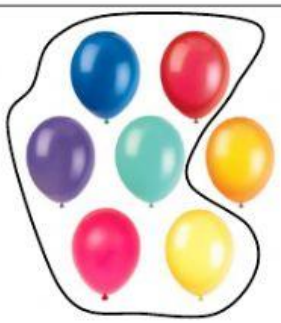	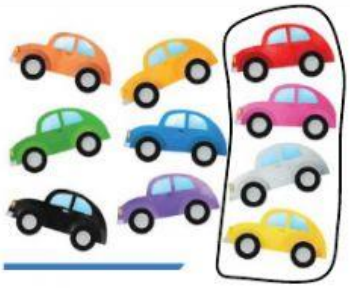