Ways to make 8

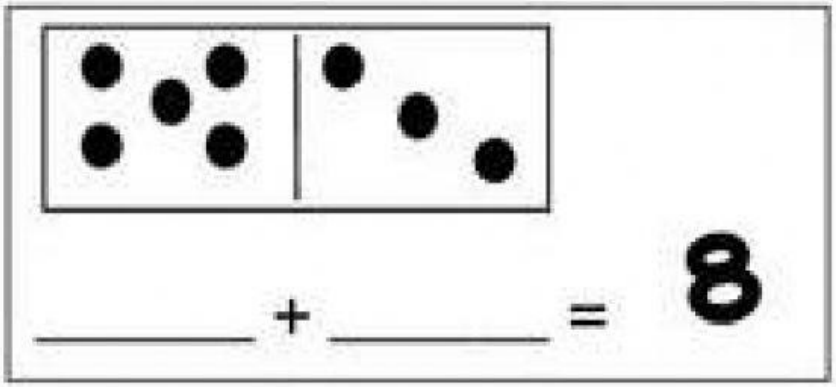

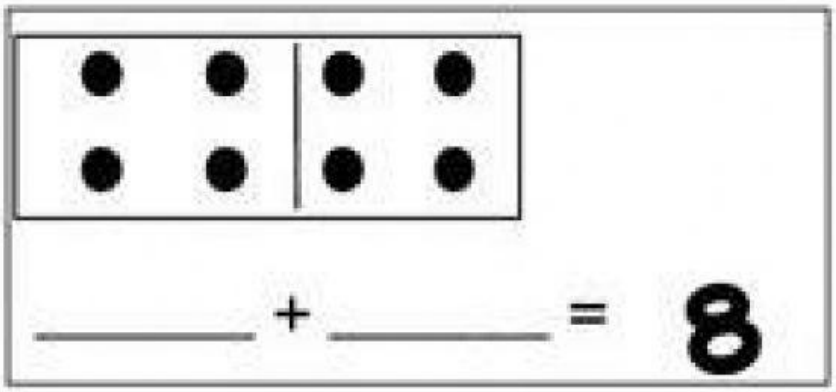

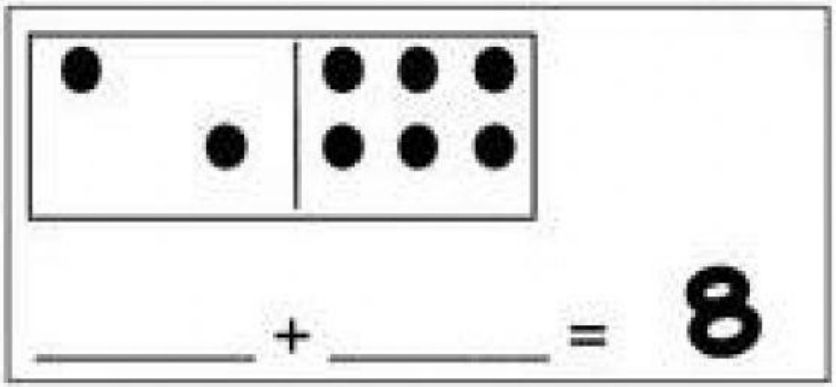

Count the dots in each box and place the correct number under each box to make 8.

2

4

6

3

4

5

LIVEWORKSHEETS