Match the times.

1	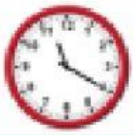	5:45	A quarter past two
2	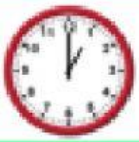	18:00	Nine Fifty Five PM
3	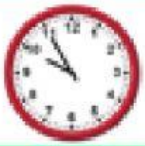	11:20	Four Thirty AM
4	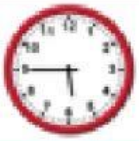	14:15	One PM
5	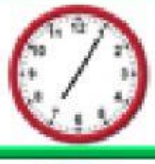	04:30	Six PM
6	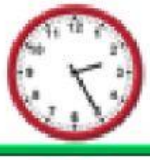	21:55	Eleven Twenty AM
7	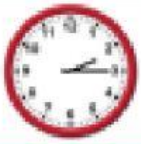	02:25	A quarter to six
8	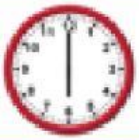	19:05	Ten past Ten AM
9	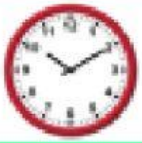	13:00	Seven-o-Five PM
10	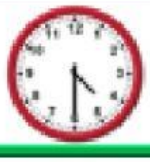	10:10	Two Twenty Five AM

Name: ..... Class: ..... Date: .....