Marque el cuadro de elementos y la cantidad que corresponde (numeral)

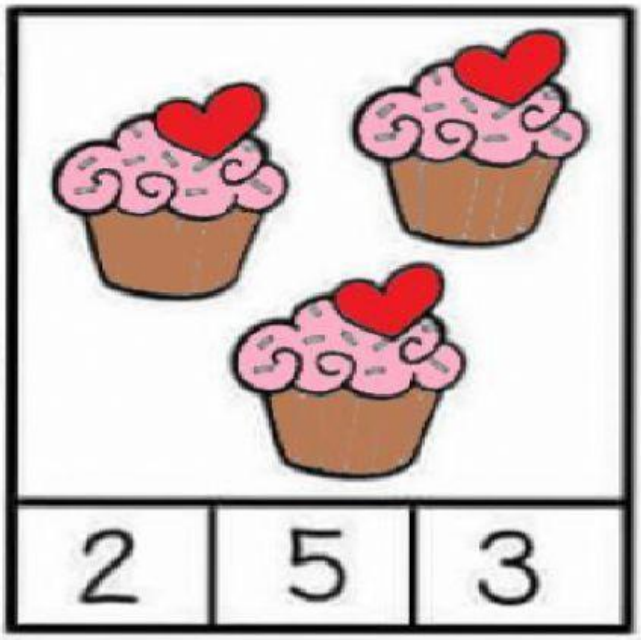

2	5	3

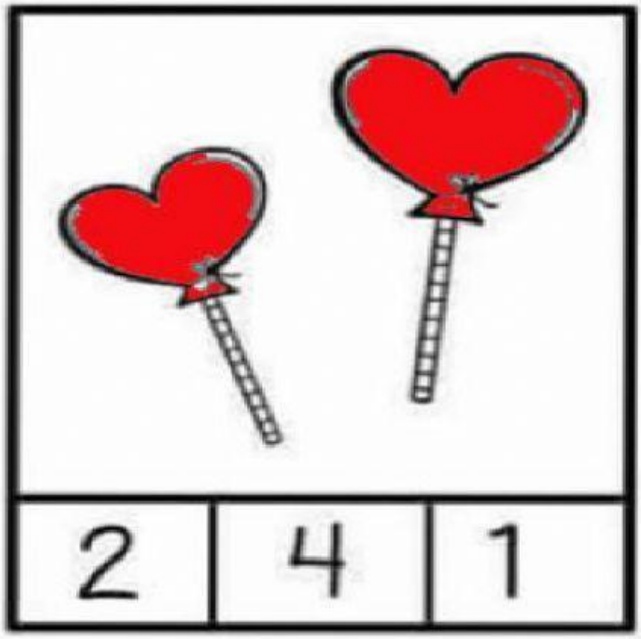

2	4	1

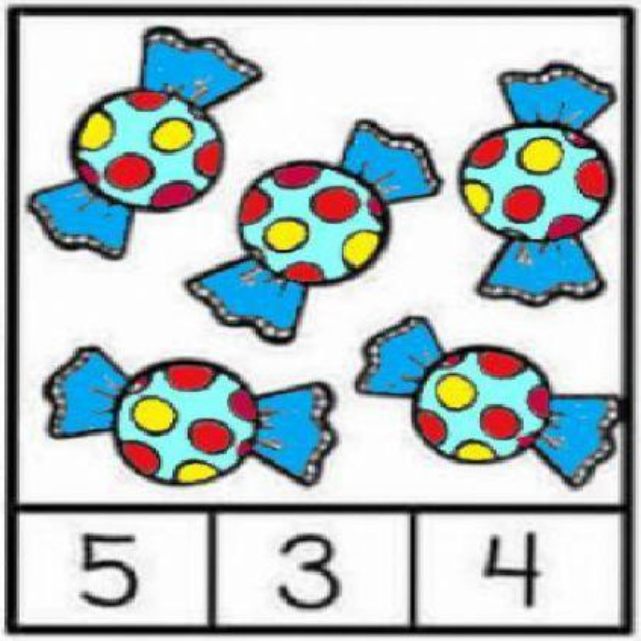

5	3	4

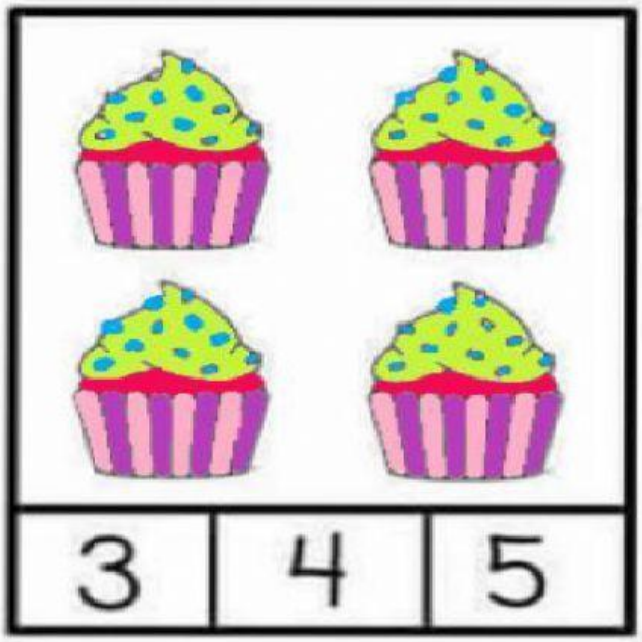

3	4	5

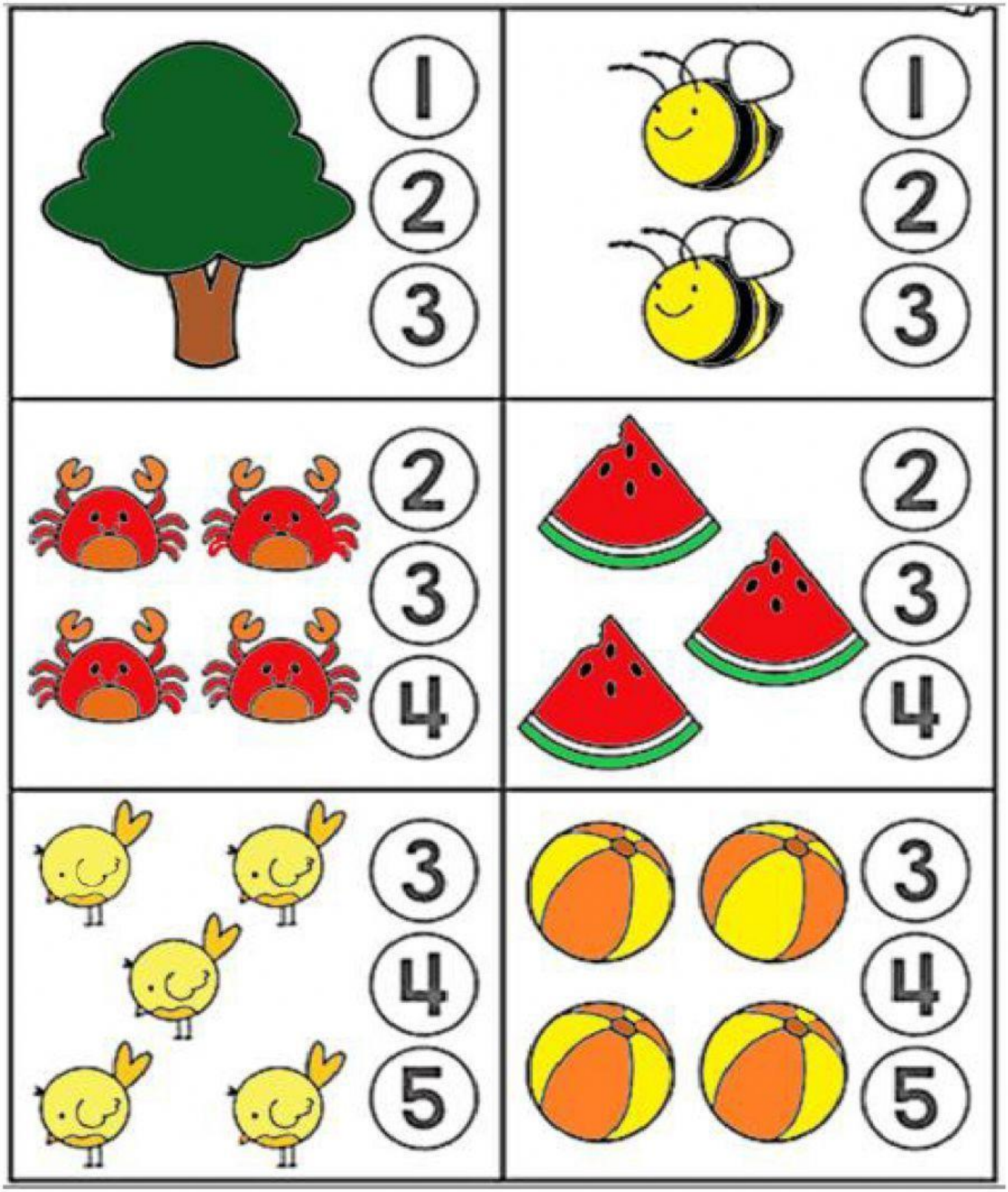

Escoje la cantidad que corresponde a la cantidad de elementos y únala mediante una línea