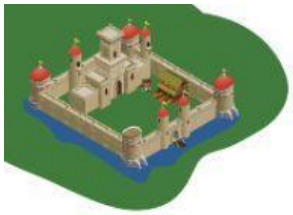

Pack: El Castillo

Cuenta y marca el número que corresponda

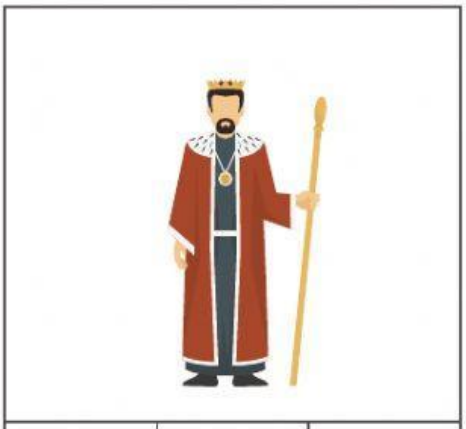

3	1	2

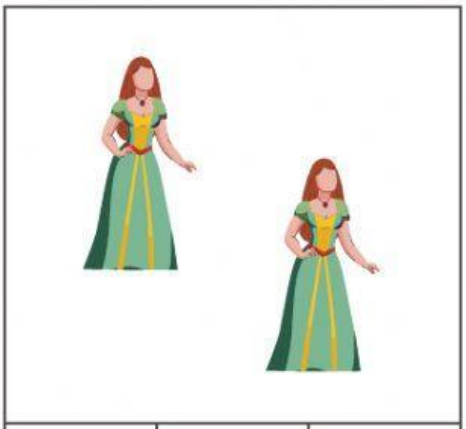

1	3	2

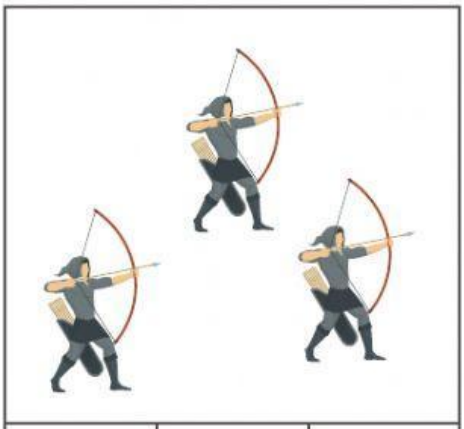

4	3	2

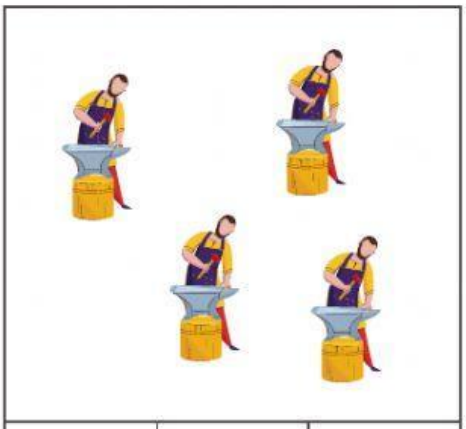

5	6	4

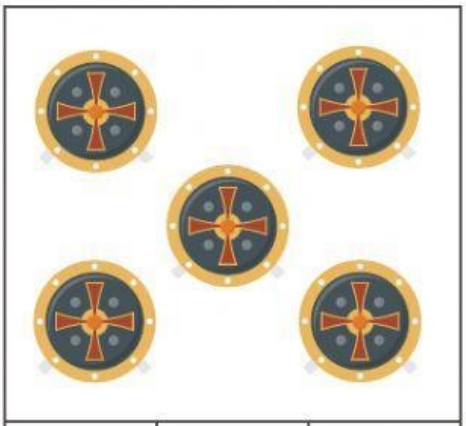

3	7	5

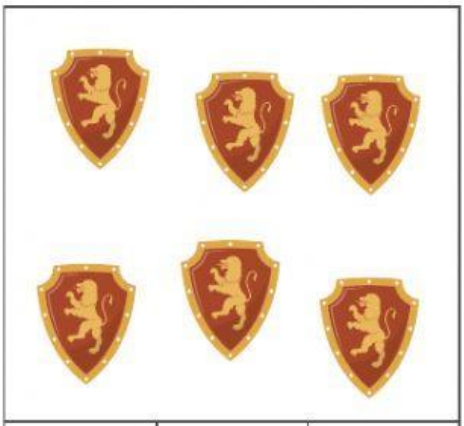

7	6	8

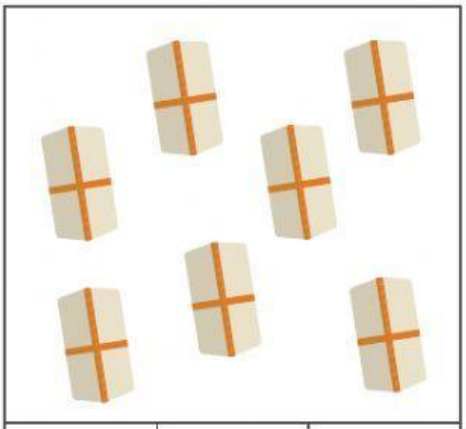

6	4	7

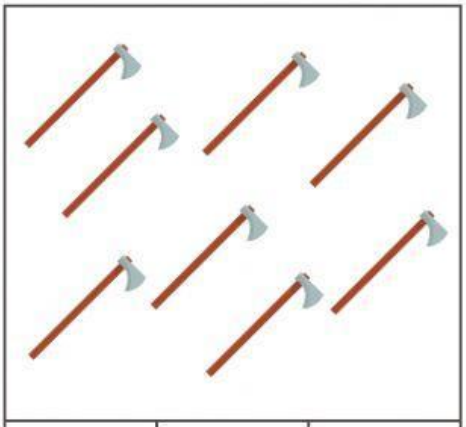

7	8	9

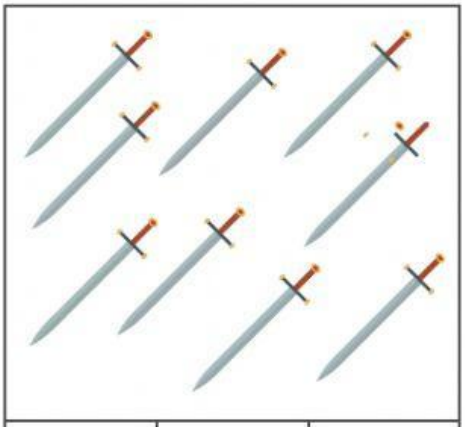

9	8	6

by Mum's Shelter