RECORTA Y UBICA EL NOMBRE DE CADA SISTEMA DONDE CORRESPONDA

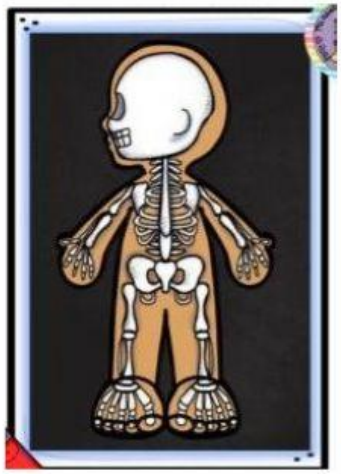

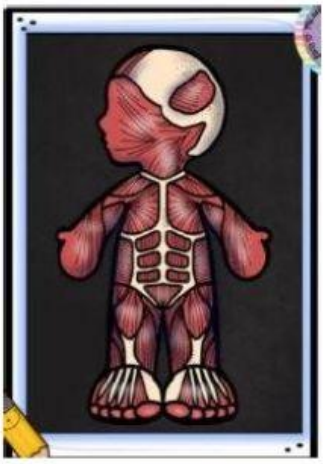

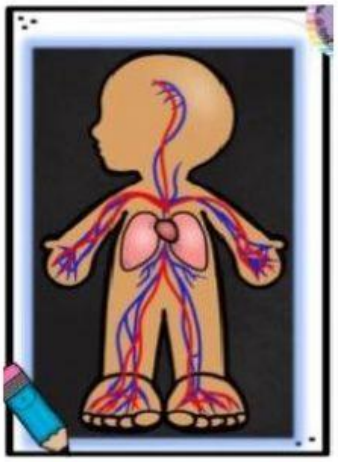

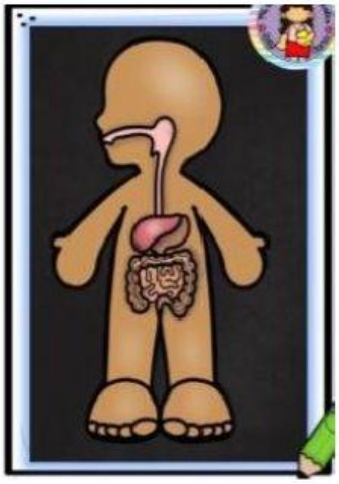

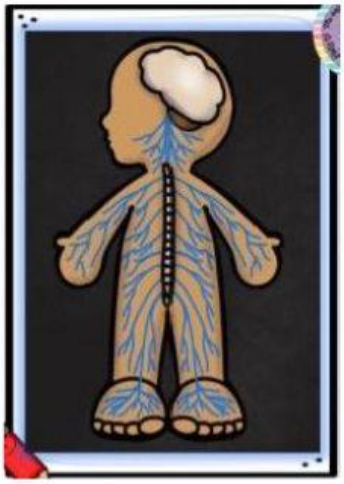

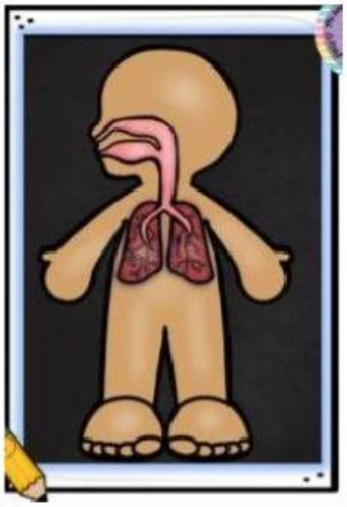

SISTEMA NERVIOSO

SISTEMA CIRCULATORIO

SISTEMA DIGESTIVO

SISTEMA MUSCULAR

SISTEMA RESPIRATORIO

SISTEMA OSEO