Name _____

Add the two groups of coins.

nickel 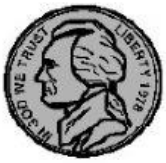	plus +	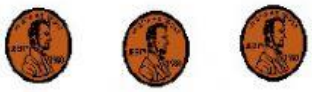	equal =	
nickel 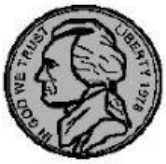	plus +	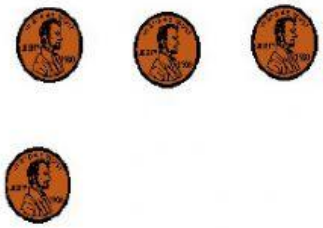	equal =	
nickel 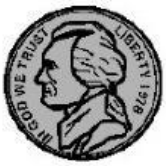	plus +	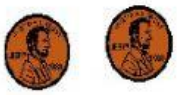	equal =	
nickel 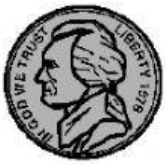	plus +	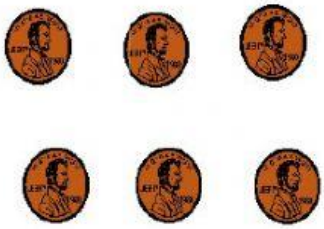	equal =	
nickel 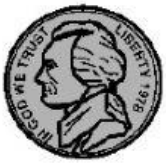	plus +	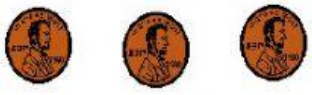	equal =	