Class -5 chapter shapes and angles

Math the shapes with correct number of sides

SHAPE	NUMBER OF SIDES
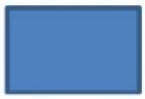	6
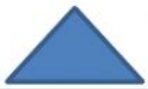	4
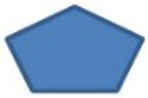	3
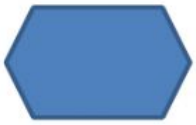	0
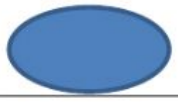	5