Calcula e **regista** nas etiquetas o valor de cada conjunto de moedas.

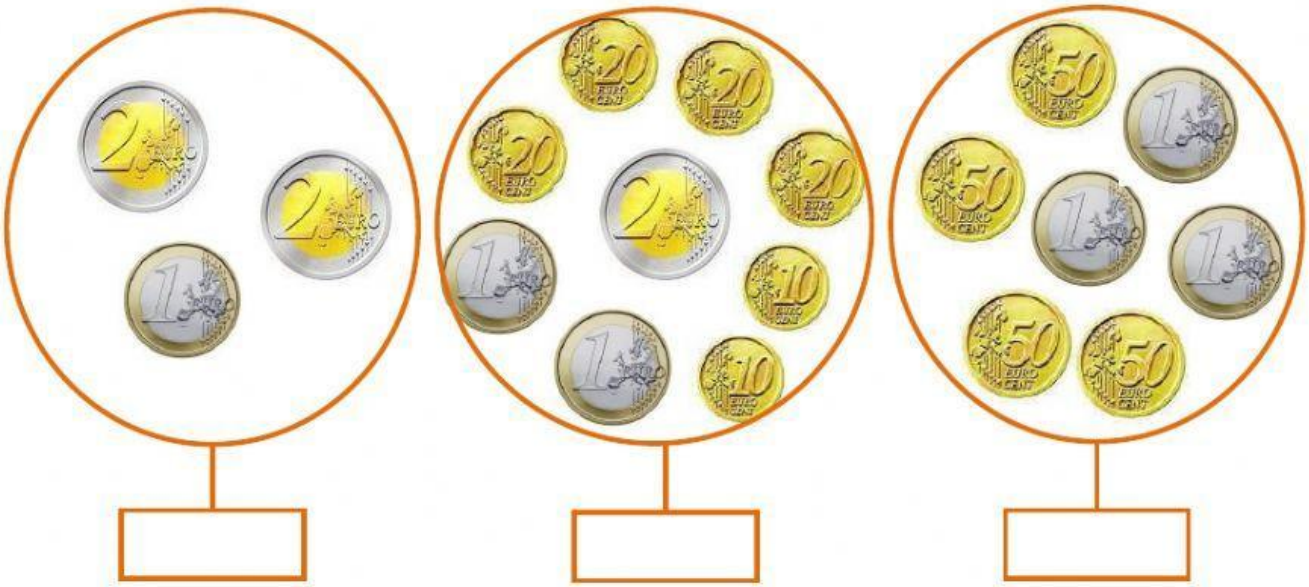

Troca, por moedas, o valor de cada moeda e da nota.

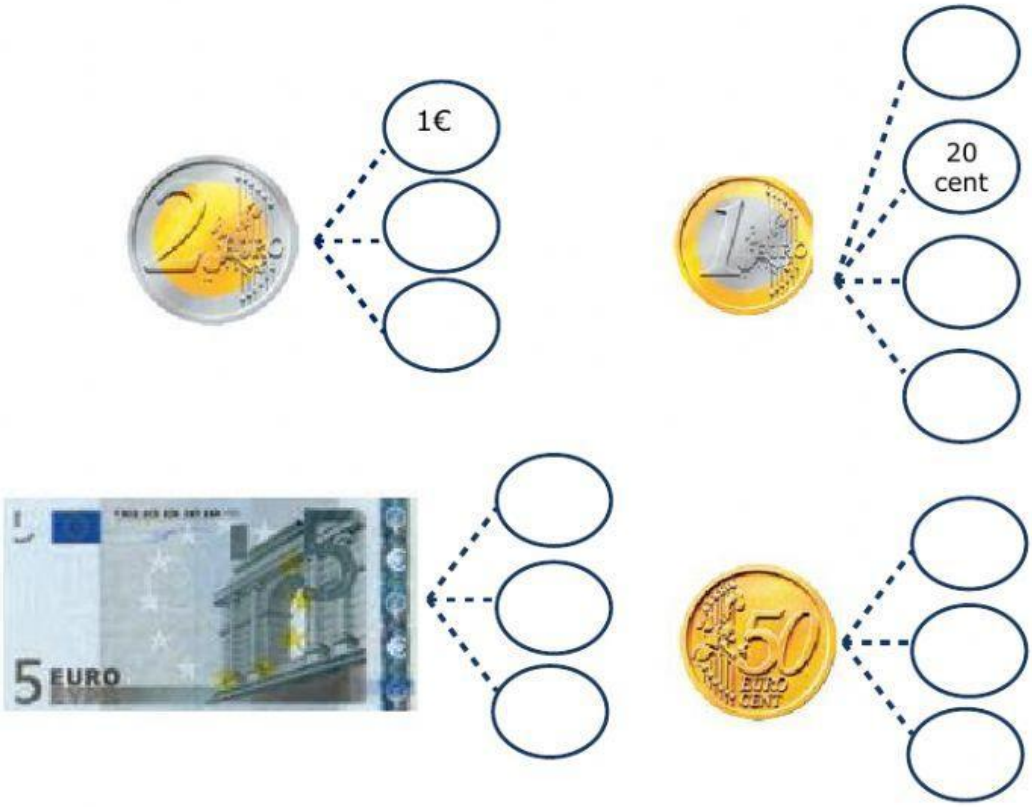

Docente de Educação Especial: Clementina Ribeiro

TRIO MAIS ALTO

• No jogo do Trio mais alto, cada jogador tira três cartas do baralho e ganha quem tiver a soma de pontos mais elevada. As figuras valem sempre 10 pontos.

Exemplos:

Gonçalo

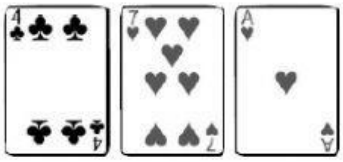

Pontos: 4 + 7 + 1 = 12

Tiago

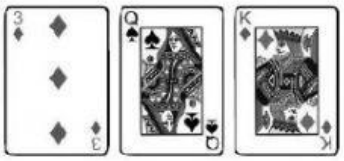

Pontos: 3 + 10 + 10 = 23

Gonçalo

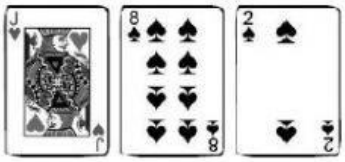

Pontos: ____ + ____ + ____ = ____

Tiago

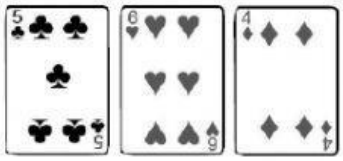

Pontos: ____ + ____ + ____ = ____

Gonçalo

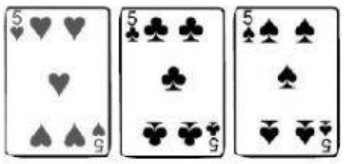

Pontos: ____ + ____ + ____ = ____

Tiago

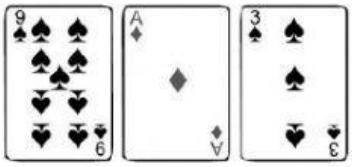

Pontos: ____ + ____ + ____ = ____

No total quem ganhou mais pontos o Tiago ou o Gonçalo?

_____

Docente de Educação Especial: Clementina Ribeiro