HALLOWEEN CUSTOMS

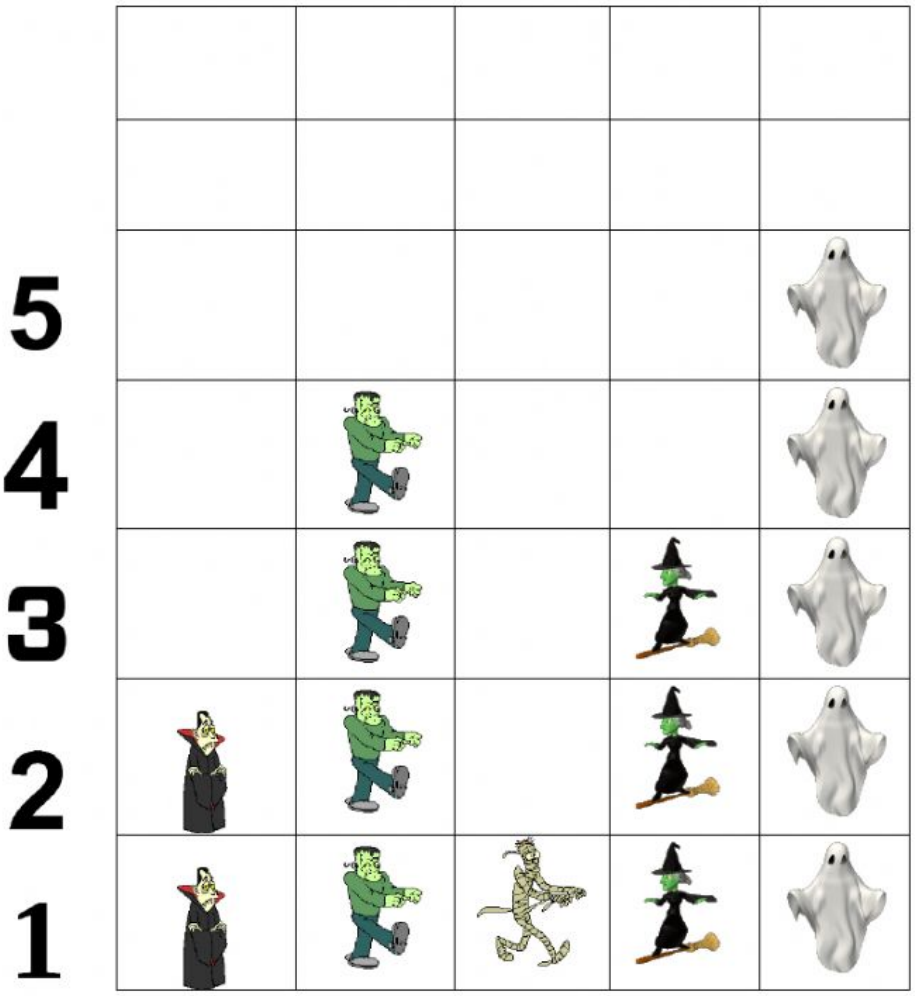

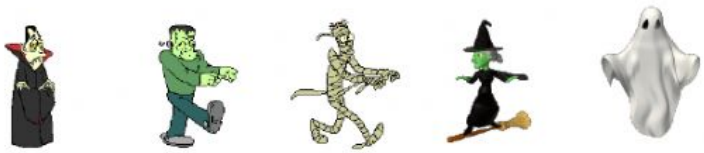

How many people dressed up like vampires? _____

How many people dressed up like monsters? _____

How many people dressed up like mummies? _____

How many people dressed up like witches? _____

How many people dressed up like ghosts? _____

Which costume was worn the most? _____

Which costume was worn the least? _____