What is the missing number?

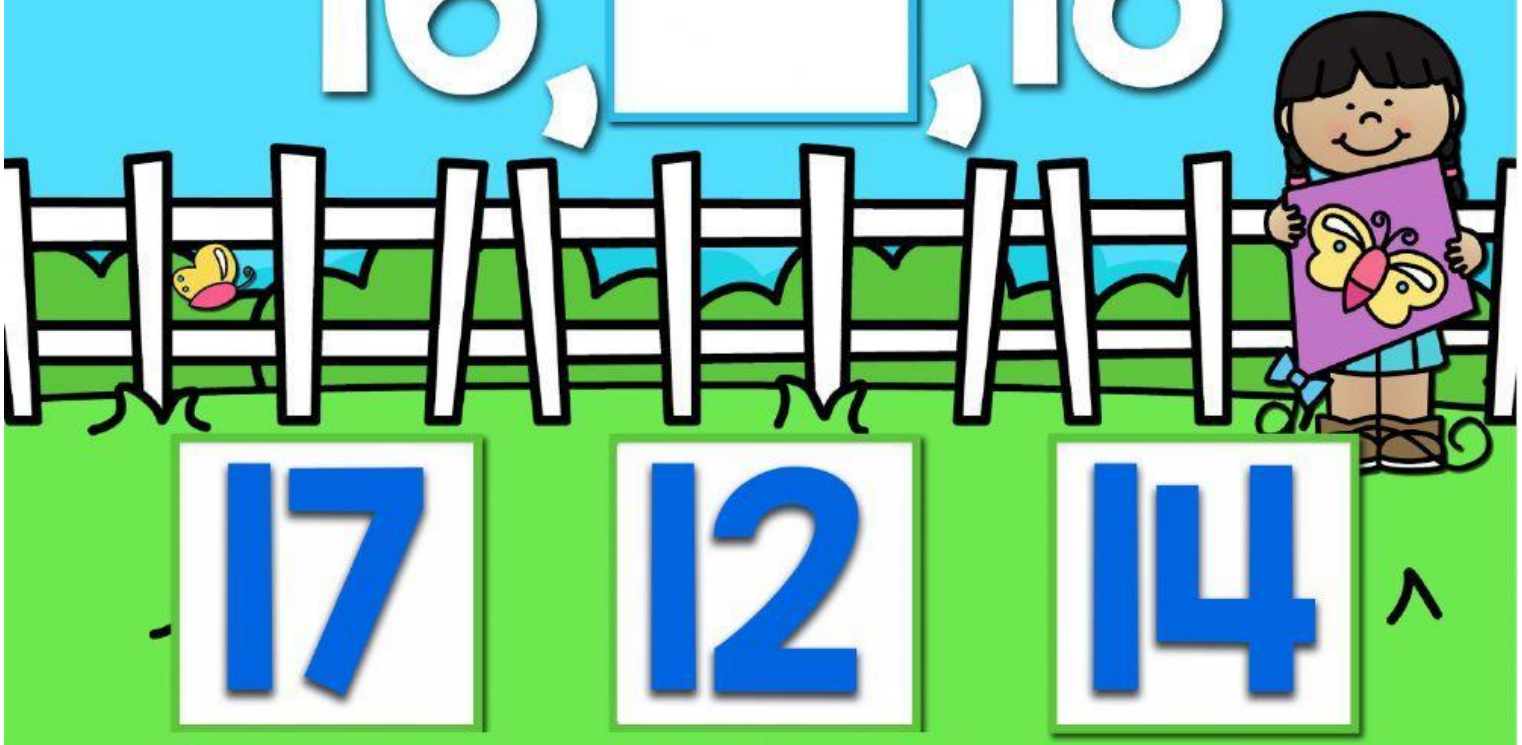

16, ☐, 18

17 12 14

Drag the correct number to the empty box.

What is the missing number?

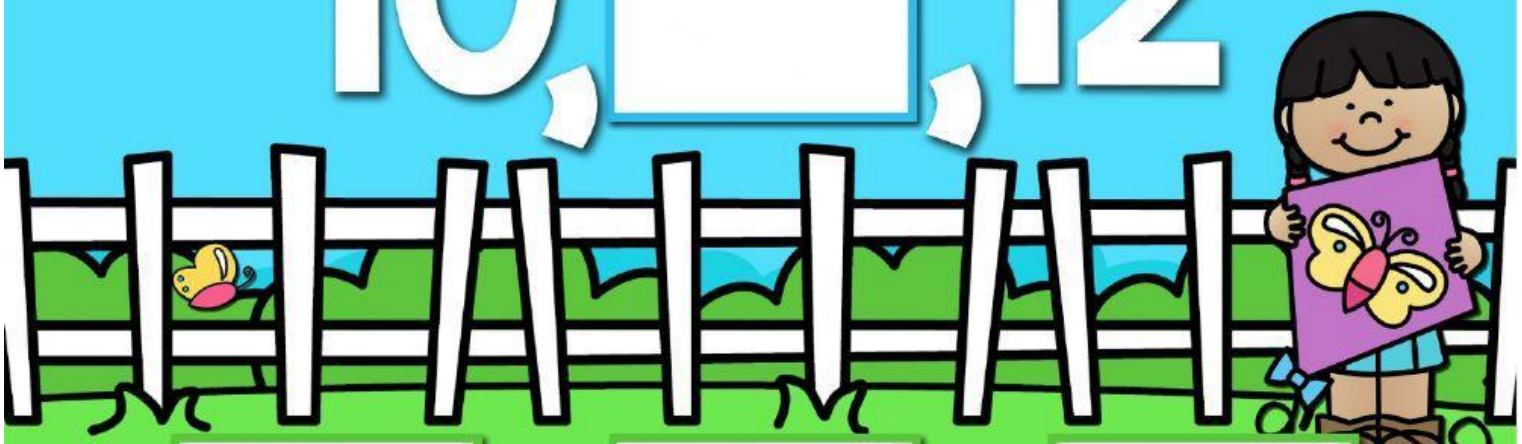

10, ☐, 12

12 11 19

Drag the correct number to the empty box.

What is the missing number?

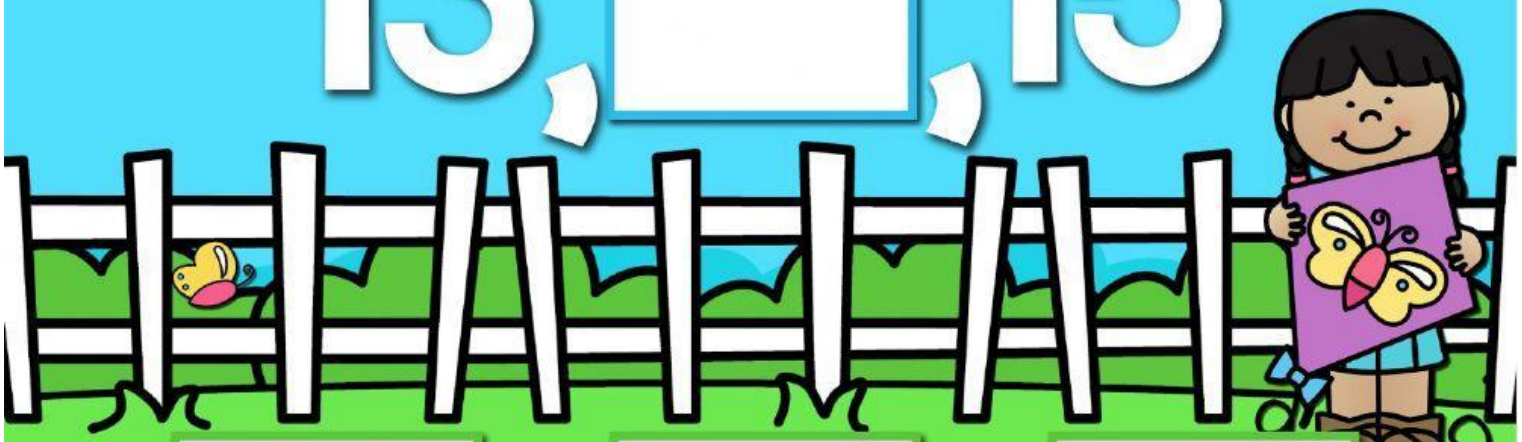

13, ☐, 15

18 13 14

Drag the correct number to the empty box.

What is the missing number?

18, ☐, 20

19 20 13

Drag the correct number to the empty box.

What is the missing number?

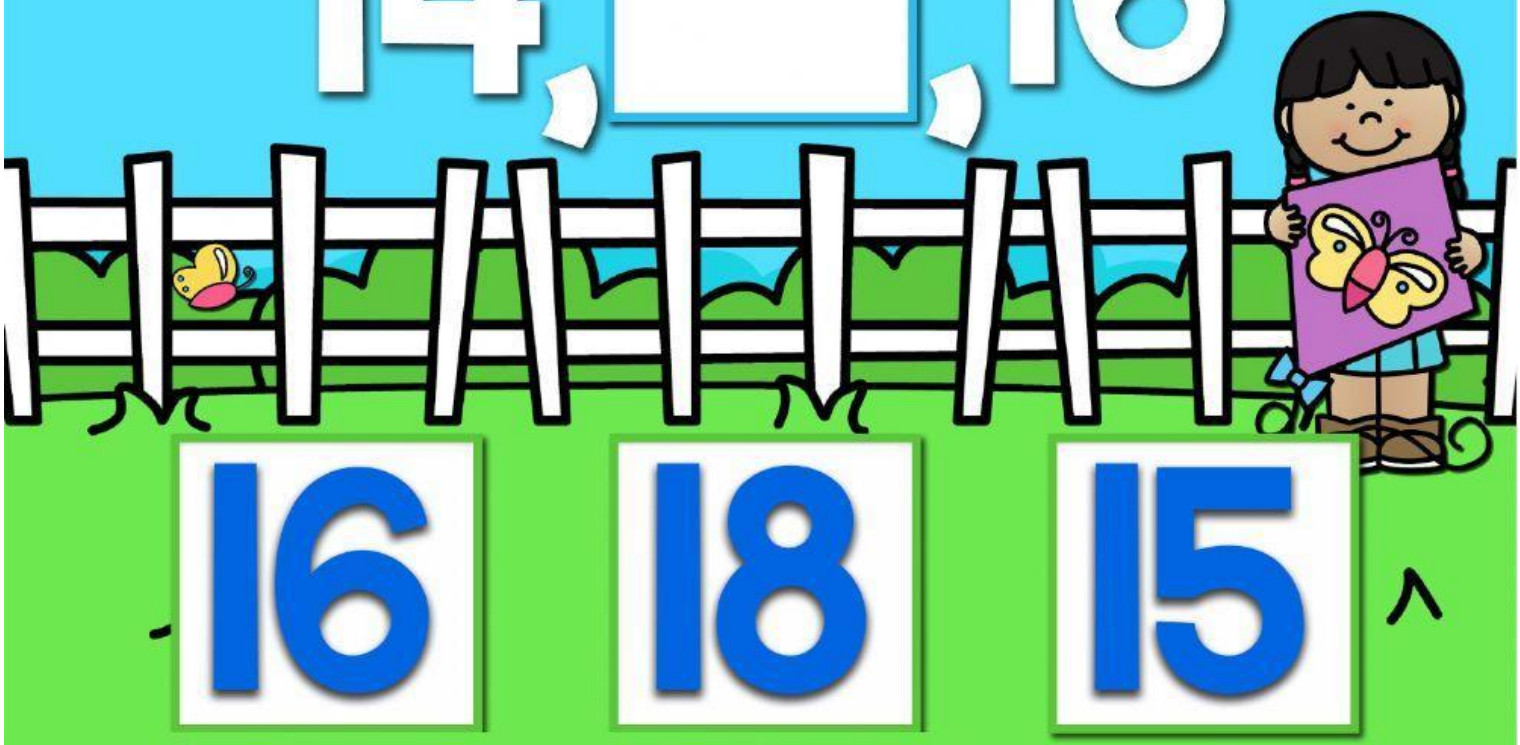

14, ☐, 16

16 18 15

Drag the correct number to the empty box.

What is the missing number?

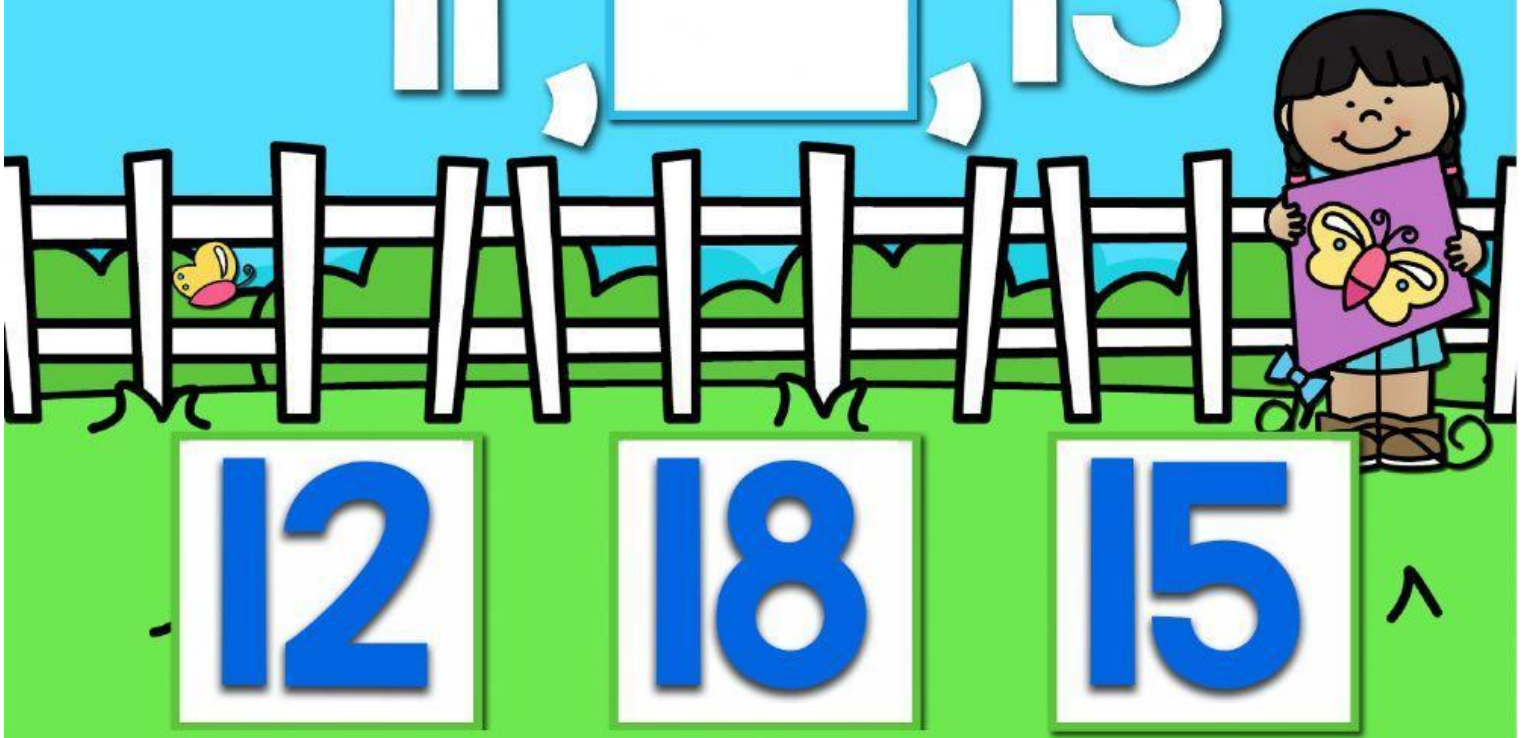

11, ☐, 13

12 18 15

Drag the correct number to the empty box.

What is the missing number?

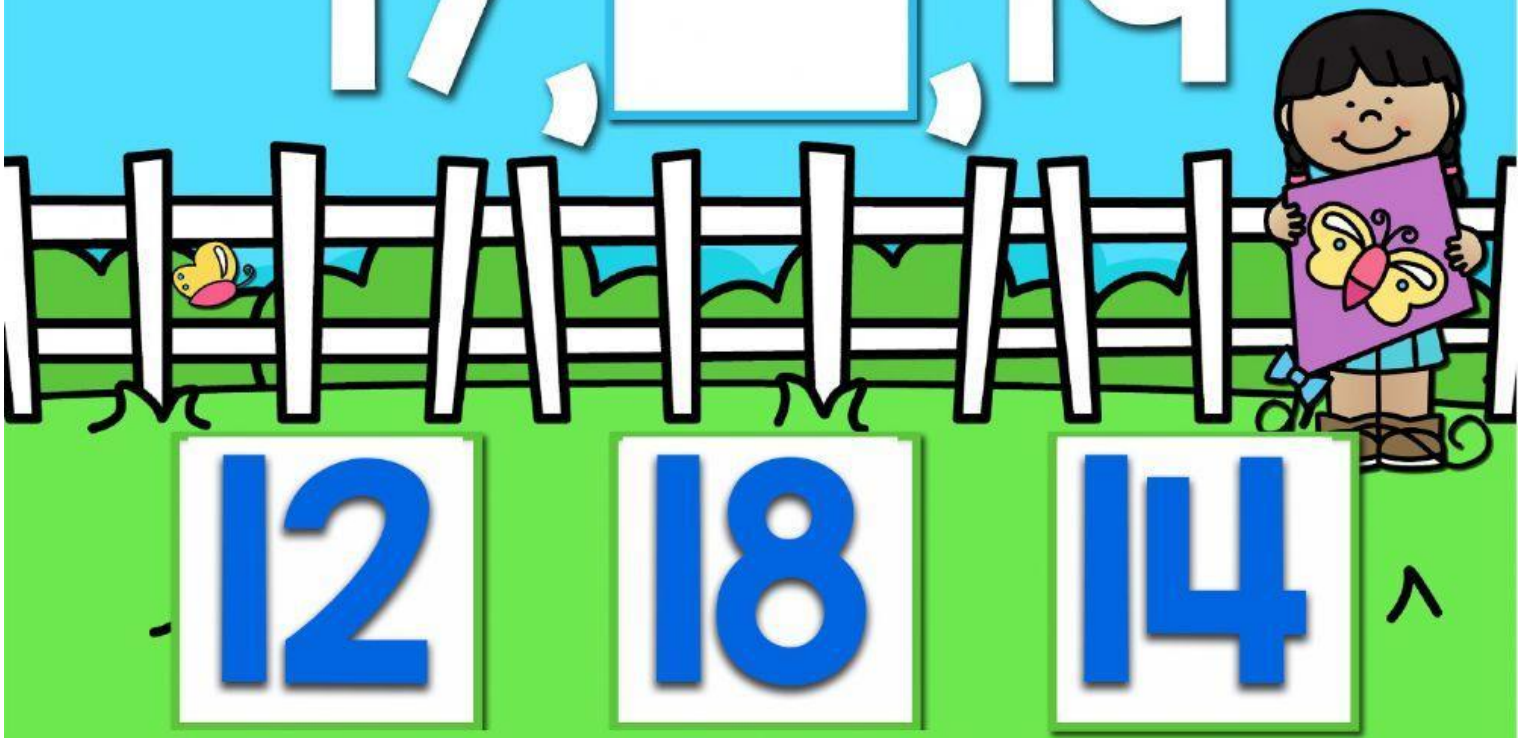

17, ☐, 19

12 18 14

Drag the correct number to the empty box.

What is the missing number?

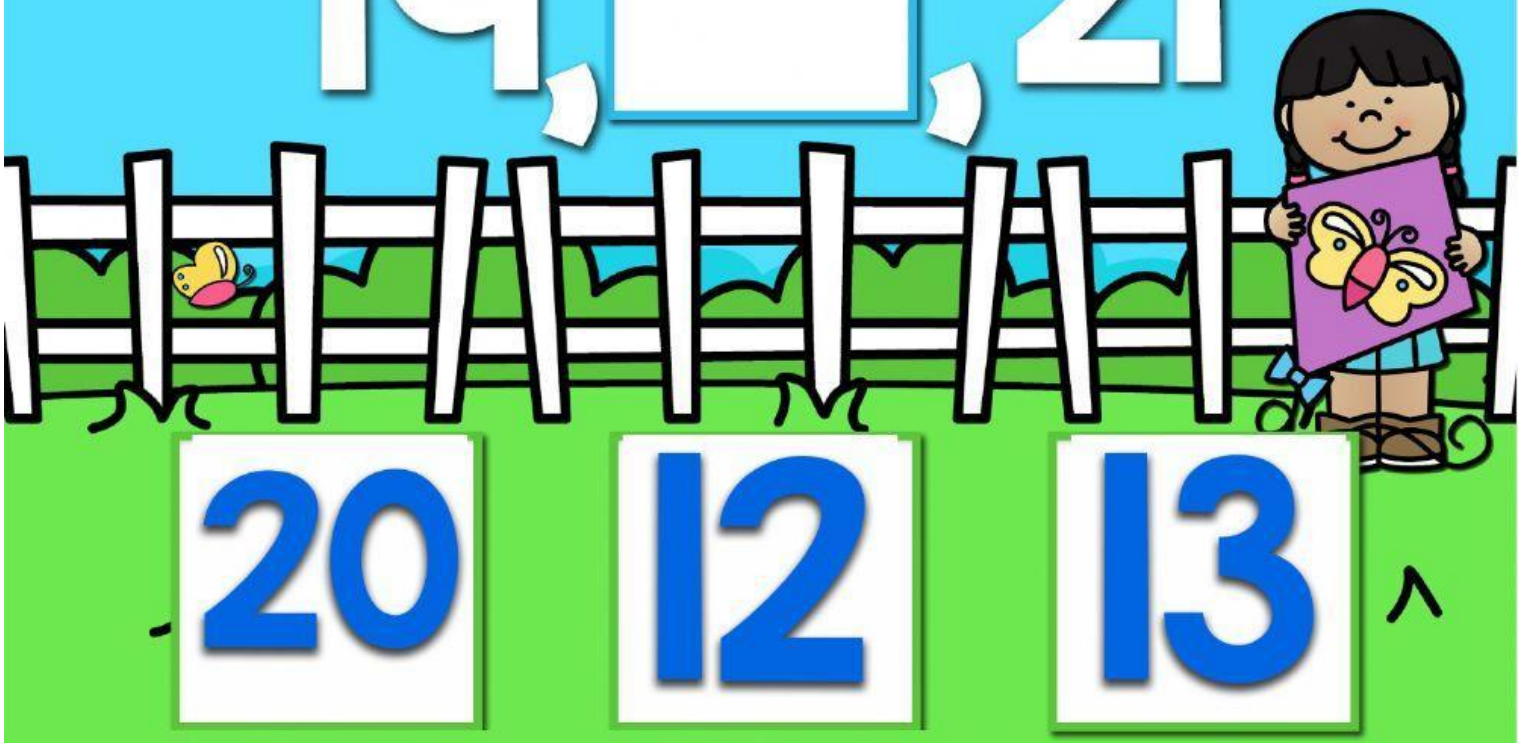

19, ☐, 21

20 12 13

Drag the correct number to the empty box.

What is the missing number?

12, ☐, 14

16 19 13

Drag the correct number to the empty box.