Fraction Models (A)

What fraction is shown in each model?

1.

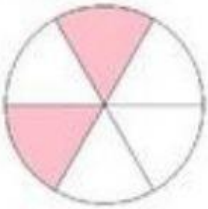

2.

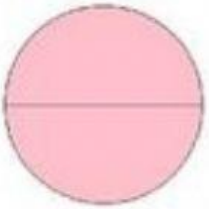

3.

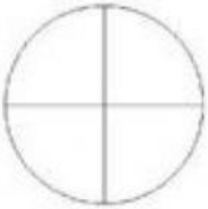

4.

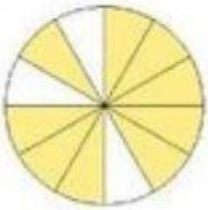

5.

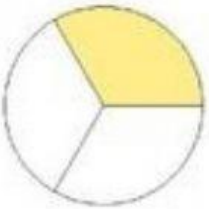

6.

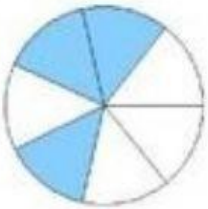

7.

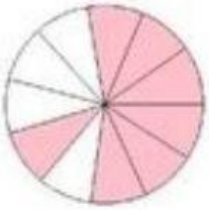

8.

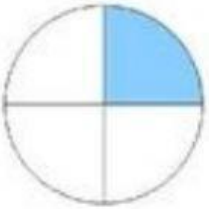

9.

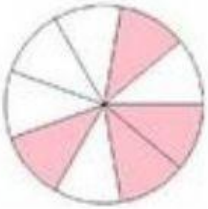

10.

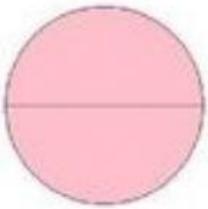

11.

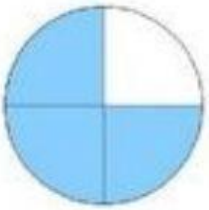

12.

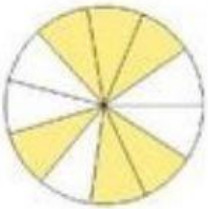